www.PapaCambridge.com

UNIVERSITY OF CAMBRIDGE INTERNATIONAL E
International General Certificate of Secondary

AGRICULTURE

Paper 1 Multiple Choice (Core)

Octo

Additional Materials: Multiple Choice Answer Sheet
Soft clean eraser
Soft pencil (type B or HB is recommended)

READ THESE INSTRUCTIONS FIRST

Write in soft pencil.
Do not use staples, paper clips, highlighters, glue or correction fluid.
Write your name, Centre number and candidate number on the answer sheet in the spaces provided unless this has been done for you.

There are **forty** questions on this paper. Answer **all** questions.
For each question there are four possible answers **A**, **B**, **C** and **D**. Choose the **one** you consider correct and record your choice in **soft pencil** on the separate answer sheet.

Read the instructions on the answer sheet very carefully.

Each correct answer will score one mark. A mark will not be deducted for a wrong answer.
Any rough working should be done in this booklet.

This document consists of **16** printed pages.

IB05 11_0600_01/3RP
© UCLES 2005
UNIVERSITY of CAMBRIDGE

[Turn over

www.PapaCambridge.com

1 What does agriculture provide for the family?

A clothing

B cooking pots

C electricity

D farm tools

2

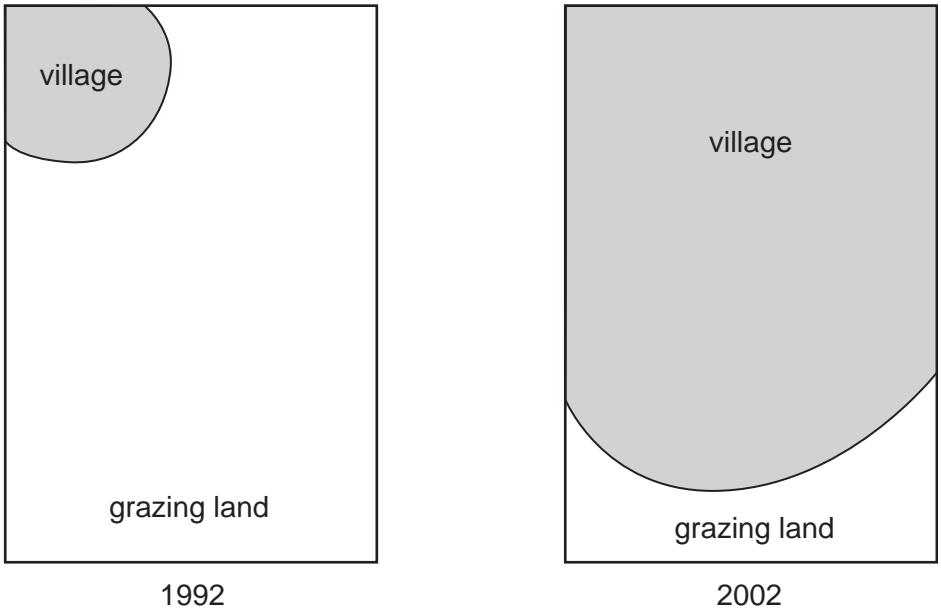

The diagram shows a plan of a village with its available grazing lan

1992 2002

Which grazing system would be the most efficient for the village to use in 2002?

A extensive

B paddock

C rotational

D zero

www.PapaCambridge.com

3

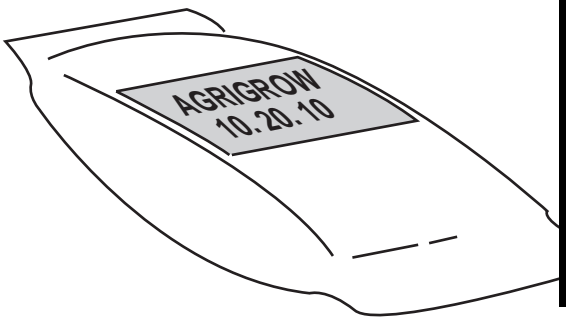

The diagram shows a bag of compound fertiliser.

Which nutrient element is supplied in the greatest amount by this fertiliser?

A magnesium

B nitrogen

C phosphorus

D potassium

4

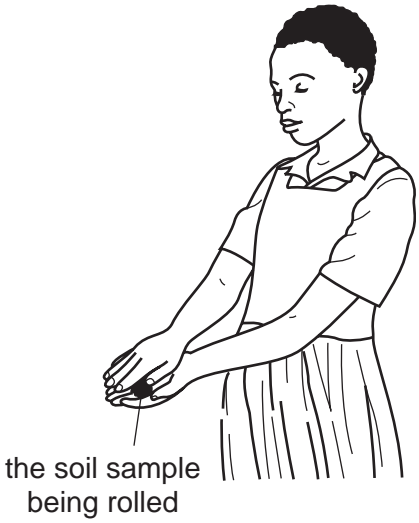

The diagram shows a handling test being carried out on a moist soil sample.

The soil feels crumbly and just holds its shape when rolled.

What is the soil type?

A clay

B compost

C loam

D sand

www.PapaCambridge.com

5 A farmer was able to plough most of his fields using one draught a

Which soil type might need the use of two draught animals?

A clay

B loam

C sand

D silt

6 The table shows a colour chart for use with a liquid pH indicator.

indicator colour	orange	yellow	bright green	dark green
pH value	5	6	7	8

A sample of soil is tested with the indicator.

Which colour will the indicator be if the soil is alkaline?

A bright green

B dark green

C orange

D yellow

www.PapaCambridge.com

7

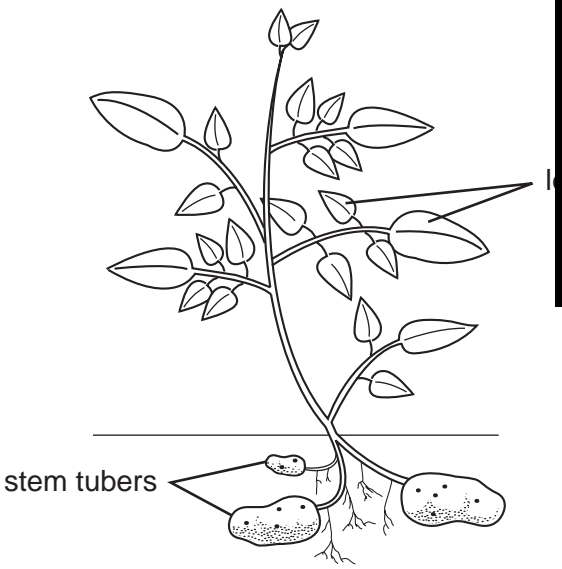

The diagram shows an Irish potato plant.

Which process transports sugar from the leaf to the tuber?

A evaporation

B respiration

C translocation

D transpiration

8

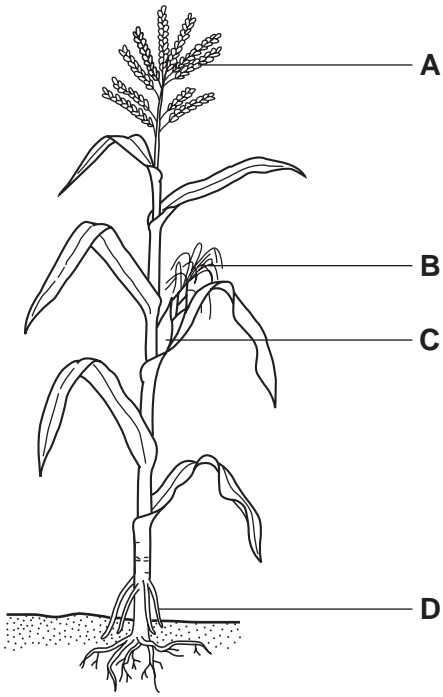

The diagram shows a maize plant.

Where are the styles?

www.PapaCambridge.com

9 Which tissue transports water through each part of a plant?

	part of the plant		
	root	stem	leaf
A	phloem	phloem	phloem
B	xylem	phloem	phloem
C	xylem	xylem	phloem
D	xylem	xylem	xylem

10 Which feature is found in wind-pollinated plants?

A brightly coloured petals

B large amounts of light pollen

C large amounts of nectar

D small, enclosed stigmas

11

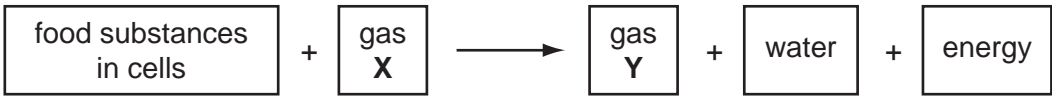

Respiration can be represented as:

What are **X** and **Y**?

	X	**Y**
A	carbon dioxide	oxygen
B	carbon dioxide	nitrogen
C	nitrogen	oxygen
D	oxygen	carbon dioxide

12 Which set of features describes a cereal plant?

	life cycle	pollination	grain content
A	annual	insect	high oil
B	annual	wind	high carbohydrate
C	perennial	insect	high carbohydrate
D	perennial	wind	high oil

www.PapaCambridge.com

13 Which of the following causes cereal crops to grow rapidly and the

A high pH

B poor drainage

C too little potash fertiliser

D too much nitrogen fertiliser

14 Which conditions are best for storage of a cereal crop?

	humidity	temperature	ventilation
A	high	cool	no air flow
B	high	warm	air flow
C	low	cool	air flow
D	low	warm	no air flow

15 A crop shows poor growth and powdery leaves.

What is the likely cause?

A a bacterial disease

B a deficiency disease

C a fungal disease

D a viral disease

16 Tristeza of citrus, tobacco mosaic and rosette of groundnut are all diseases caused by

A bacteria.

B fungi.

C nematodes (eelworms).

D viruses.

www.PapaCambridge.com

17 The table shows the recommended rates of use for a herbicide c
may be applied to the soil at the time of sowing or later when the s

soil type	application rate when sowing / kg per hectare	appl seedling
clay, clay-loam	4.0	
sand, sandy-loam	3.0	

A farmer has a four hectare field. It has a heavy soil.

How much herbicide should he apply after the cereal crop has emerged?

A 12.0 kg **B** 14.0 kg **C** 16.0 kg **D** 18.0 kg

18 Which structures absorb the products of digestion?

A ducts

B glands

C ureters

D villi

19

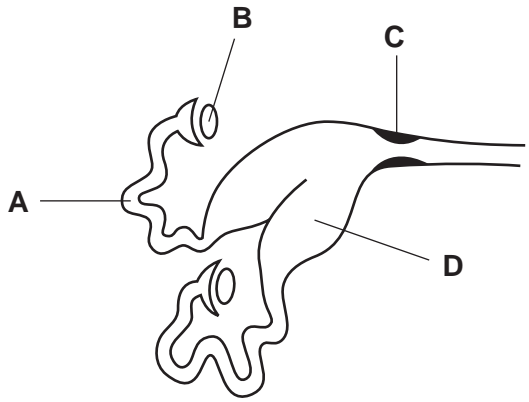

The diagram shows the internal reproductive organs of a farm animal.

Where is the ovum fertilised by a sperm?

www.PapaCambridge.com

20

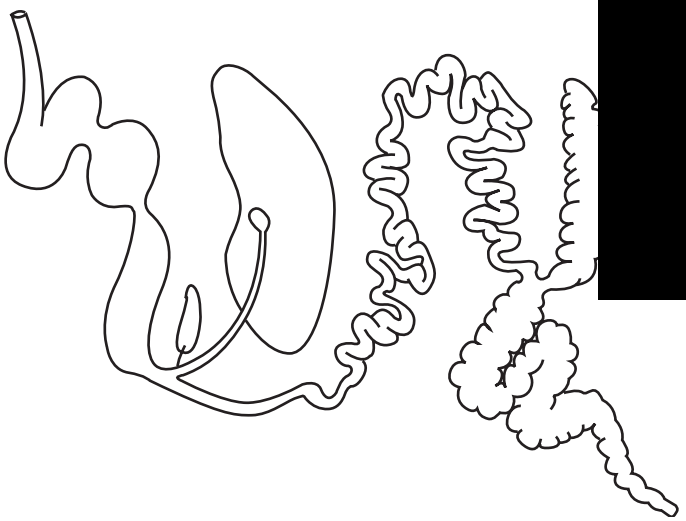

The diagram shows the digestive system of a goat which did not de

What would the animal be unable to do?

A absorb water

B break down fibre

C digest food

D produce bile

21

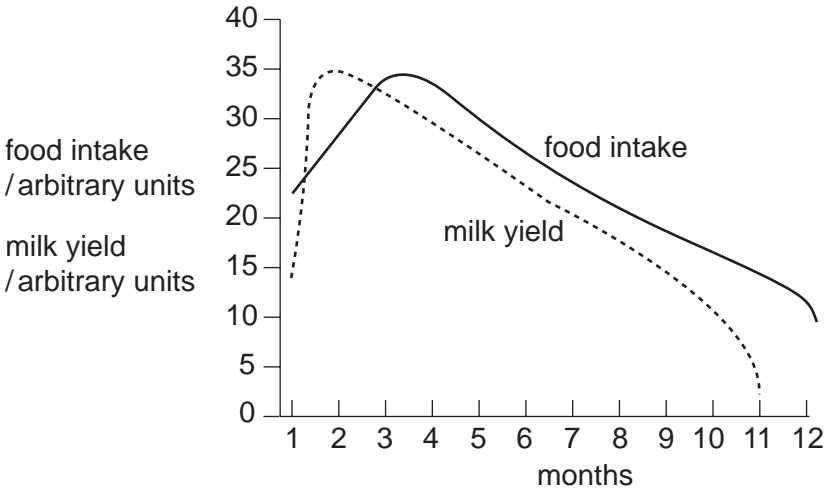

The graph compares the amount of food eaten and the milk yield of a dairy cow after calving.

What would happen to the body weight of the cow between months 1 and 3?

A decrease

B increase then decrease

C increase

D stay the same

www.PapaCambridge.com

22 Which poultry leg shows signs of ill health?

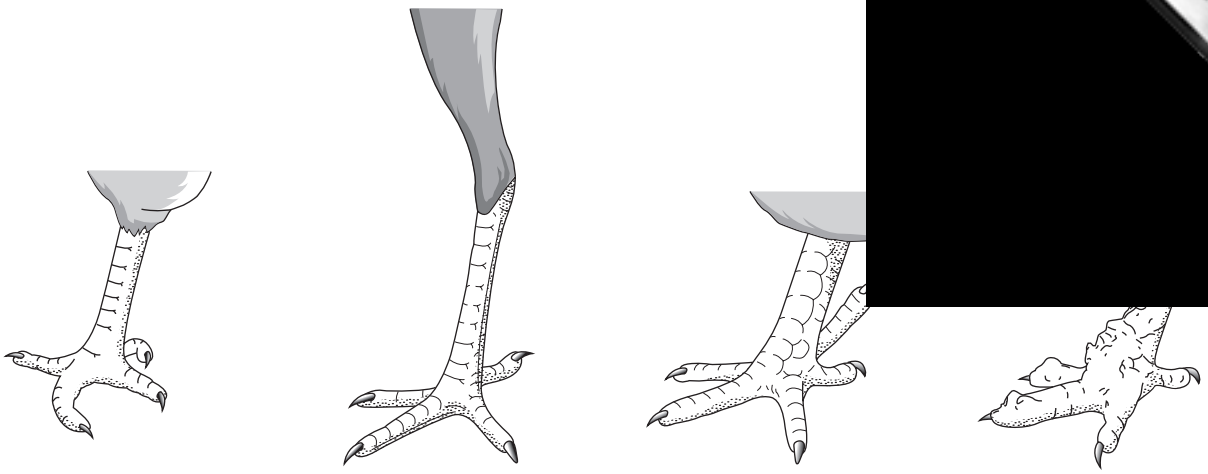

A **B** **C** **D**

23

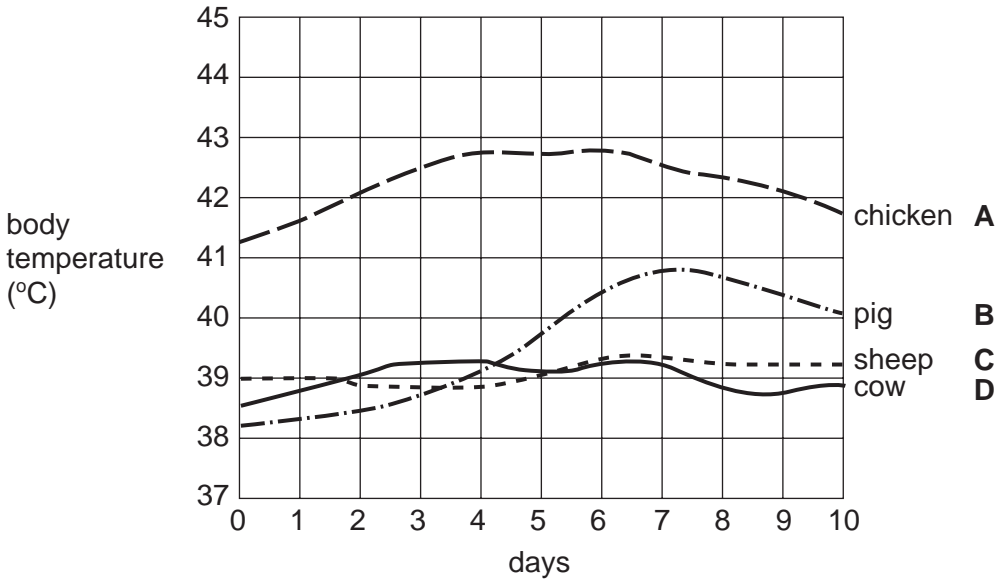

The table shows the normal body temperatures of four types of livestock.

	temperature / °C
chicken	40.5 – 43.0
cow	38.5 – 39.5
pig	38.0 – 39.5
sheep	38.5 – 40.5

The graph shows variations in body temperature over several days.

Which animal has shown signs of ill health?

www.PapaCambridge.com

24 Which food is a bulk ration?

A fish meal

B bean meal

C hay

D wheat

25

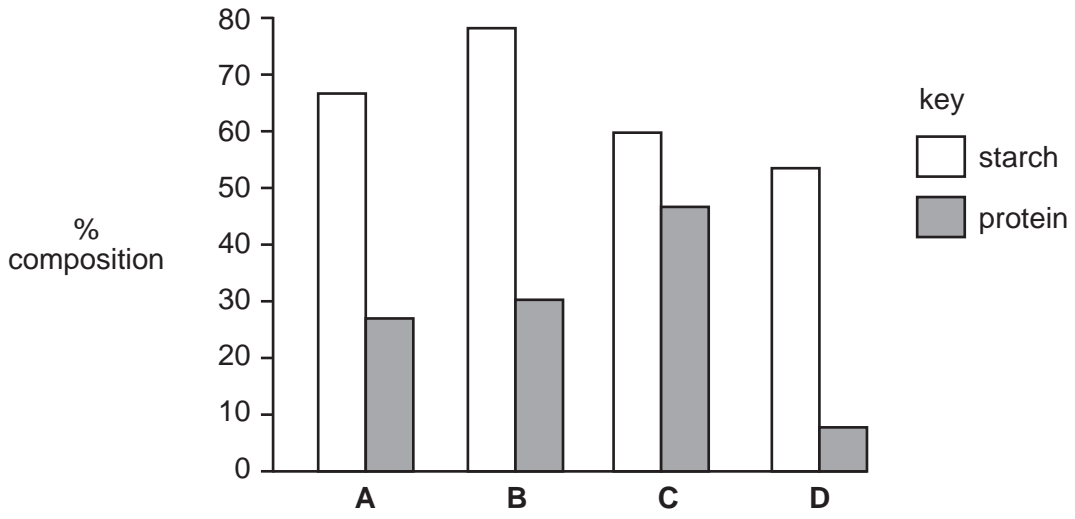

The diagram shows the composition of four concentrated feedstuffs.

Which feedstuff is best for a lactating cow?

26 The table lists four types of food given to livestock.

Which group provides food with the highest protein content?

A	cassava pumpkins swede roots
B	fish meal groundnut cake soya bean meal
C	haulms hay straw
D	maize mahangu (millet) meal sorghum meal

www.PapaCambridge.com

27 In sheep the allele for long wool is dominant to the allele for short w

Which of these matings would result in a ratio of three long wool la

A The ewes were heterozygous and the ram was homozygous fo

B The ewes were homozygous and the ram was heterozygous fo

C The parents were heterozygous for wool length.

D The parents were homozygous for long wool.

28

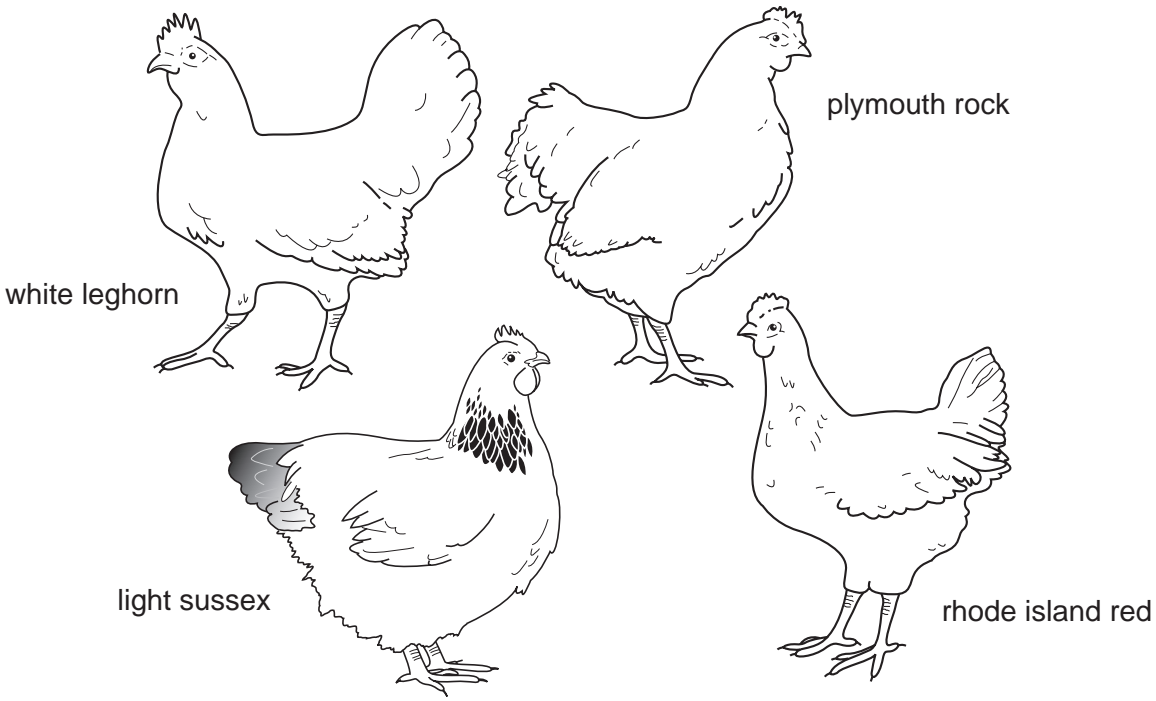

The diagram shows four breeds of chicken.

What causes the differences in their shape?

A climate

B diet

C gametes

D genes

29 What could best improve the stock carrying capacity of pasture land?

A extensive grazing

B high stocking rate

C removal of fences

D rotational grazing

www.PapaCambridge.com

30 What is most likely to occur on overstocked grassland?

A increased grass growth

B increased milk yields

C increased soil drainage

D increased soil erosion

31

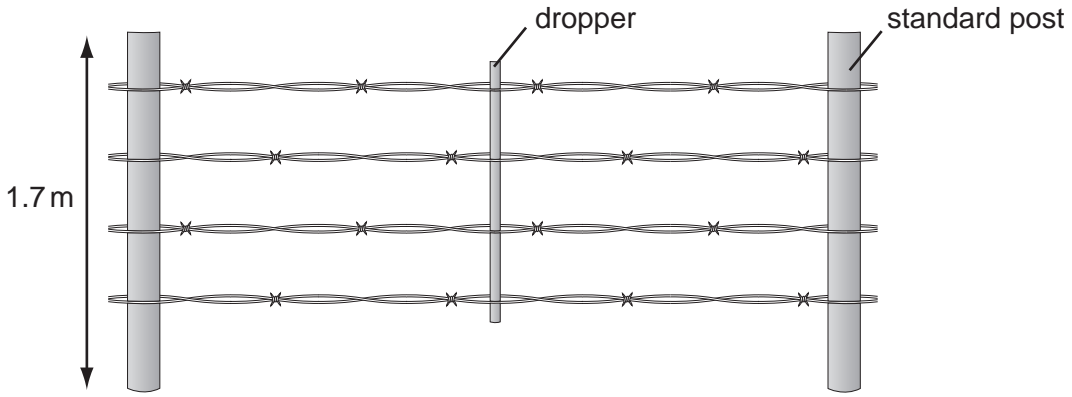

The diagram shows a stock fence.

What is the function of the dropper?

A to allow movement in the fence

B to keep small animals within the fence

C to keep the wire tight

D to use less wire

32 What is mixed with water and cement to make concrete blocks?

A sand and clay

B sand and lime

C small stones and clay

D small stones and sand

33 A floor for a livestock building is made using concrete, hardcore (large stones) and sand.

Starting at the bottom, in what order are these materials laid?

A	hardcore	concrete	sand
B	hardcore	sand	concrete
C	sand	concrete	hardcore
D	sand	hardcore	concrete

www.PapaCambridge.com

34

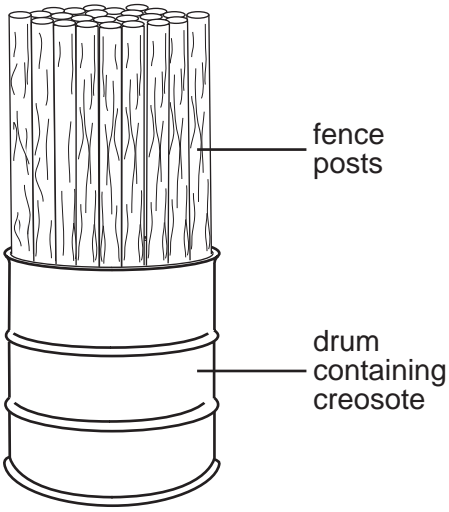

The diagram shows a method for treating wooden fence posts.

Why is this treatment done?

A to improve the appearance of the posts

B to keep the posts straight

C to make the posts increase in size

D to prevent the posts rotting

35 Which outlet pipe would drain the reservoir most quickly?

A

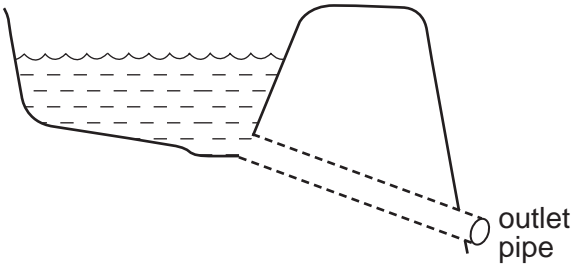

B

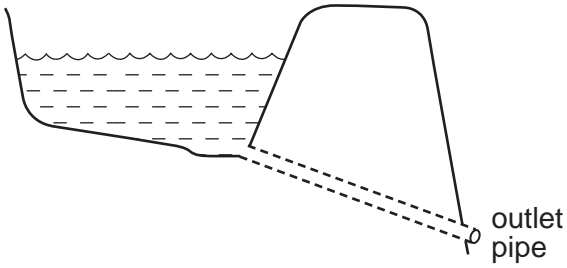

C

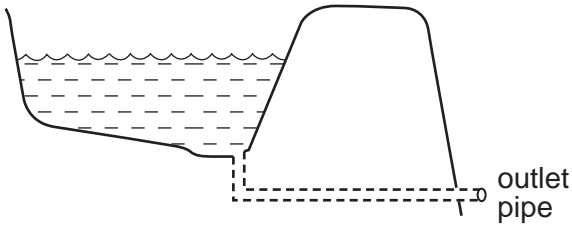

D

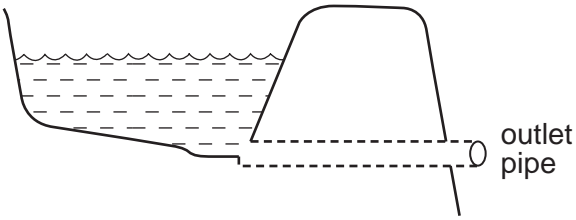

www.PapaCambridge.com

36

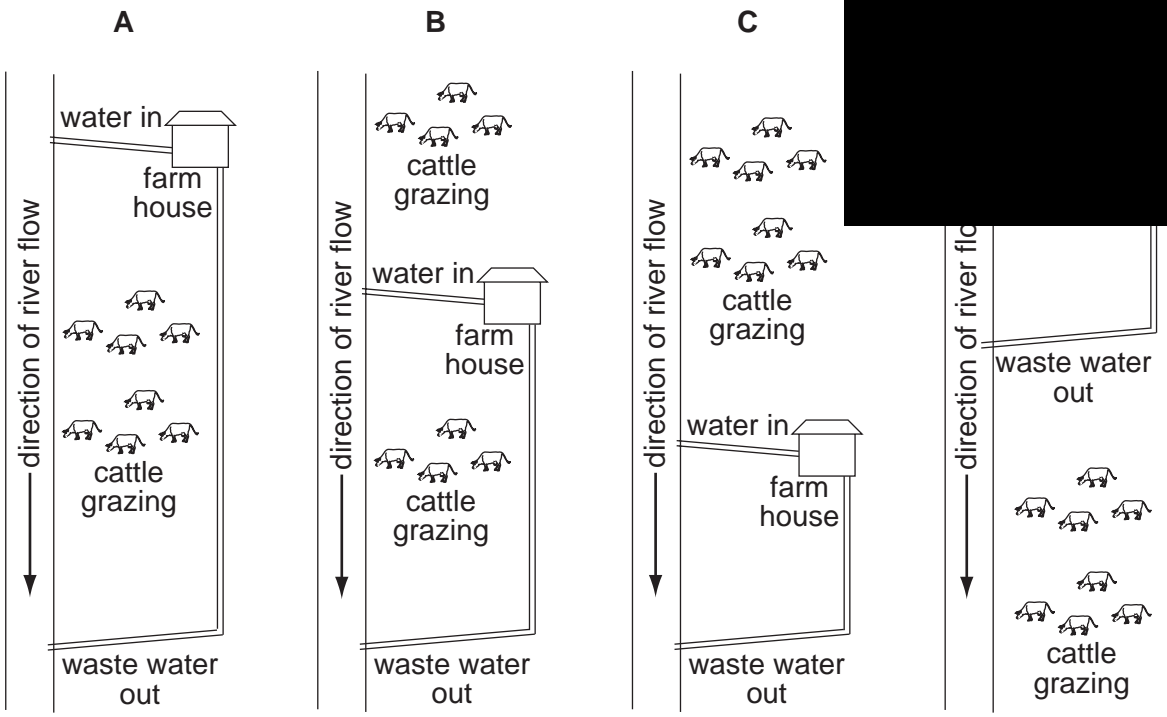

A farm house and grazing cattle obtain their water from a river.

Which arrangement of land use provides clean water for both?

37

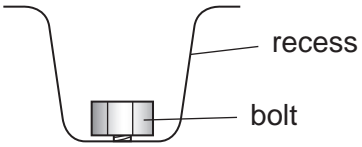

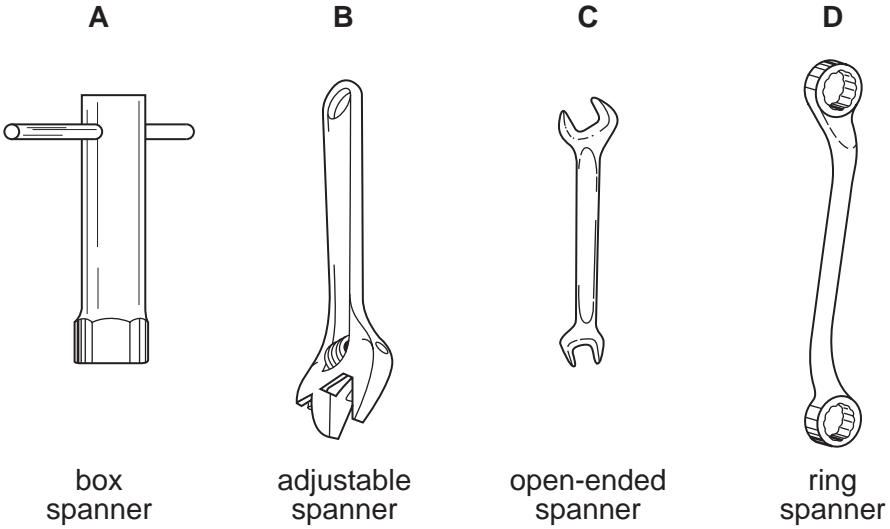

The diagrams show four types of spanner (not drawn to scale).

Which spanner should be used to tighten a bolt in a recess?

www.PapaCambridge.com

38 Which knot is used to shorten a rope when securing a load?

A

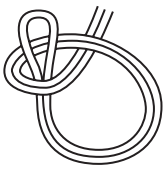

B

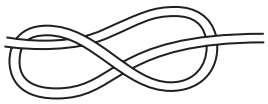

C

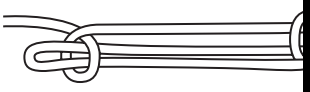

39 Which wheel arrangement best balances the cart for drawing by an ox?

A

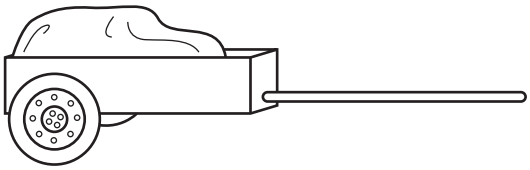

B

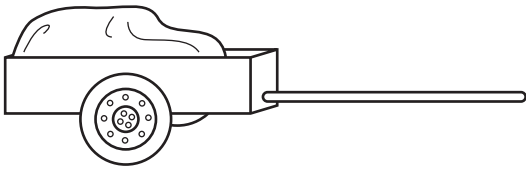

C

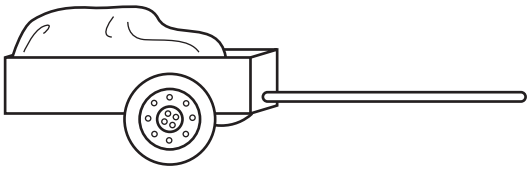

D

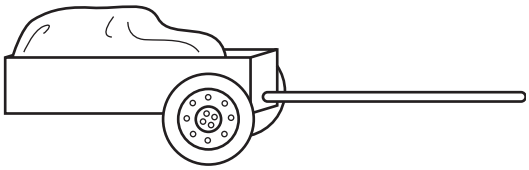

40 When are agricultural prices highest?

A when demand is greater than supply

B when demand is low and quality is high

C when quality is low and supply is high

D when supply is greater than demand

Copyright Acknowledgements:

Question 37 Figures 17 & 18 (p.43) from "*Farm Machinery 2/e*" by Harris, A.G. (1974) By permission of Oxford University Press.
Diagrams A & C , © '*East African Agriculture'*, p. 255, Macmillan Education Ltd 1987

Permission to reproduce items where third-party owned material protected by copyright is included has been sought and cleared where possible. Every reasonable effort has been made by the publisher (UCLES) to trace copyright holders, but if any items requiring clearance have unwittingly been included, the publisher will be pleased to make amends at the earliest possible opportunity.

University of Cambridge International Examinations is part of the University of Cambridge Local Examinations Syndicate (UCLES), which is itself a department