UNIVERSITY OF CAMBRIDGE INTERNATIONAL EXAMINATIONS
International General Certificate of Secondary Education

BIOLOGY

Paper 6 Alternative to Practical **0610/06**

October/November 2006

Candidates answer on the Question Paper.
No Additional Materials are required **1 hour**

Candidate Name

Centre Number

Candidate Number

READ THESE INSTRUCTIONS FIRST

Write your Centre number, candidate number and name on **all** the work you hand in.

Write in dark blue or black pen.

You may use a pencil for any diagrams or graphs.

Do **not** use staples, paper clips, highlighters, glue or correction fluid.

DO **NOT** WRITE IN THE BARCODE.

DO **NOT** WRITE IN THE GREY AREAS BETWEEN THE PAGES.

Answer **all** questions.

At the end of the examination, fasten all your work securely together.

The number of marks is given in brackets [ ] at the end of each question or part question.

For Examiner's Use	
1	
2	
3	
Total	

This document consists of **8** printed pages and **4** blank pages.

© UCLES 2006
UNIVERSITY of CAMBRIDGE International Examinations

For Examiner's Use

1

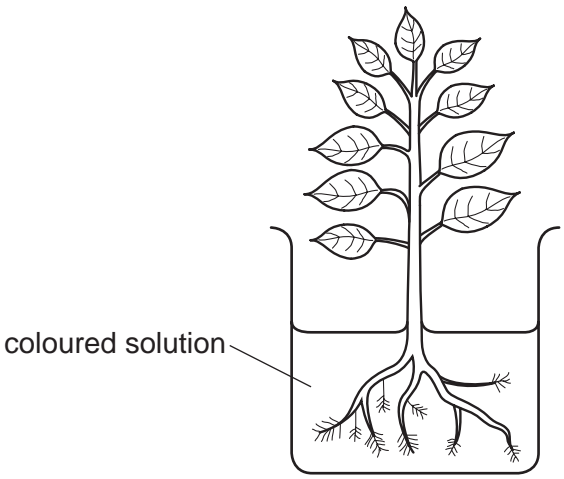

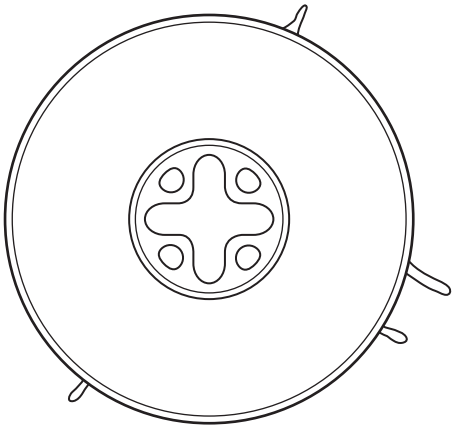

Fig. 1.2 shows a section of a root and Fig. 1.3 shows a section of a stem.

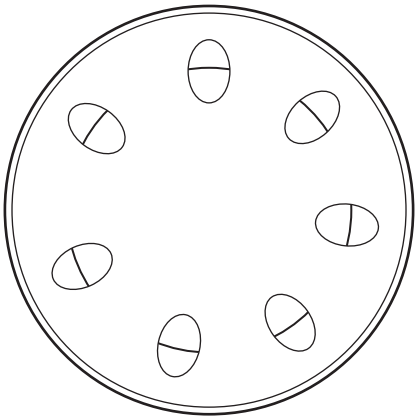

Fig. 1.2

Fig. 1.1 shows a young plant with its roots submerged in a container filled with a solution containing mineral salts and a coloured dye.

(not to scale)

Fig. 1.1

root

stem

Fig. 1.3

(a) **(i)** Shade in the tissue to identify where the coloured solution may be found in the section of the root, Fig. 1.2 and stem, Fig. 1.3.

[2]

(ii) Name the tissue, in both Fig. 1.2 and Fig. 1.3, that you have shaded.

..... [1]

For Examiner's Use

(b) **(i)** Name the structures through which most of the solution will be absorbed into the roots.

..... [1]

(ii) Indicate by means of an arrow on Fig. 1.1, **one** place where these structures are shown. [1]

(c) Describe how you would compare the rate of uptake of the coloured solution by the plant in Fig. 1.1 with another plant that has had its roots cut off.

.....

.....

.....

.....

.....

.....

.....

.....

..... [6]

[Total: 11]

For Examiner's Use

2

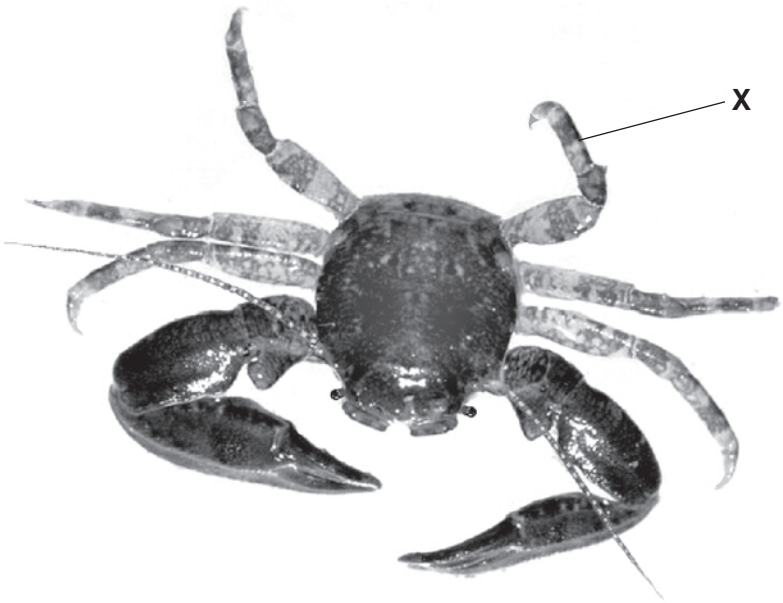

Fig. 2.1

Fig. 2.1 shows the upper surface of an animal.

(a) Make a large drawing of the body of this animal and the leg labelled **X.**

Label **one** of the eyes and **two** features of the back leg.

[6]

For Examiner's Use

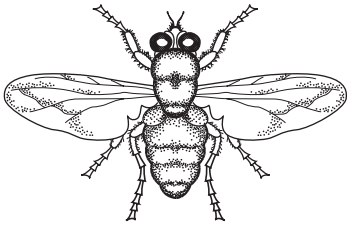

Figs. 2.2, 2.3 and 2.4, show other examples of the same group (phylum). Each belongs to a different sub-group (class).

Fig. 2.2

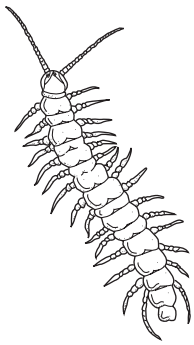

Fig. 2.3

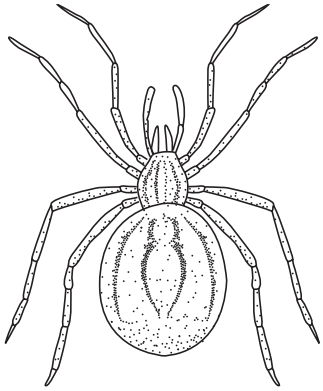

Fig. 2.4

[these animals are not all drawn to the same scale]

(b) (i) Name the main group (phylum) to which these animals belong.

..... [1]

(ii) Describe **one** feature that is characteristic of **all** these animals.

..... [1]

(iii) Complete the table to indicate **one** special feature which makes each sub-group (class) different from all the others.

Fig. 2.2	Fig. 2.3	Fig. 2.4

[3]

(iv) Name each sub-group (class).

Fig. 2.2 .....

Fig. 2.3 .....

Fig. 2.4 ..... [3]

[Total: 14]

For Examiner's Use

3

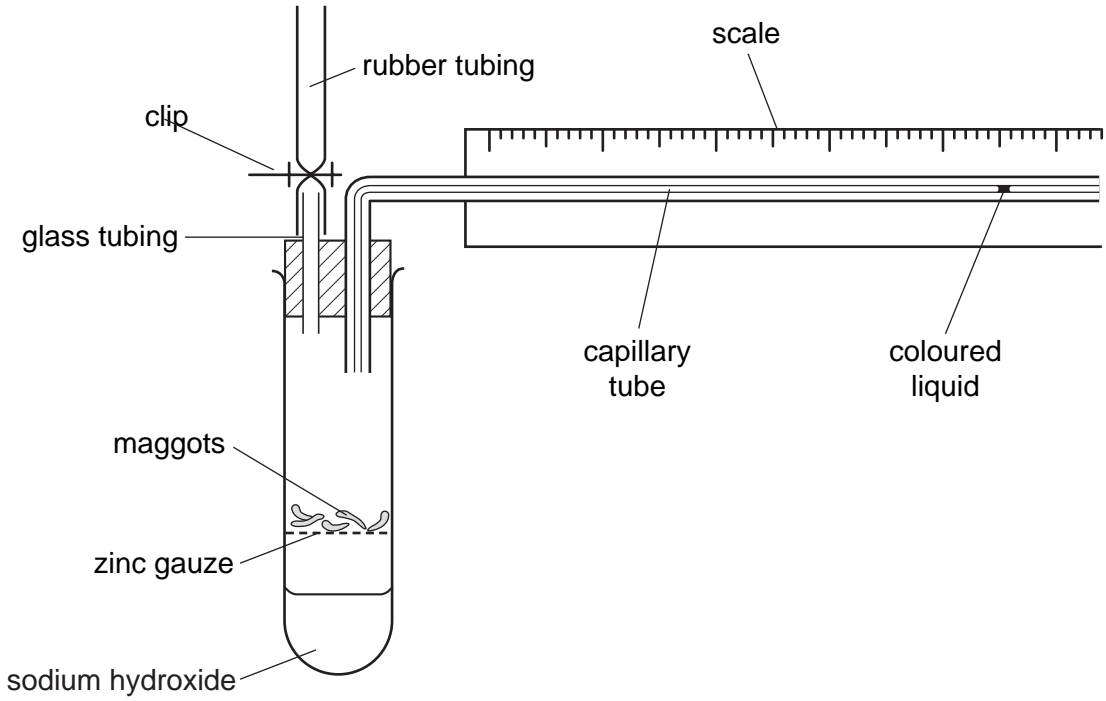

Fig. 3.1

Fig. 3.1 was set up with a number of respiring maggots placed in the large test tube. The apparatus was left for 20 minutes and then a drop of coloured liquid was introduced into the capillary tube as shown.

During the next 5 minutes, the drop of coloured liquid moved along the capillary tube. The sodium hydroxide absorbs carbon dioxide.

(a) **(i)** Explain why the drop of coloured liquid moved towards the test tube.

.....

.....

.....

.....

..... [3]

(ii) Describe a suitable control for this investigation.

.....

.....

..... [2]

BLANK PAGE

Question 3 continues on page 8

A second sample of maggots was used in an experiment to show the effect of different temperatures on respiration. The distance that the drop of coloured liquid moved along the capillary tube was measured over a period of 60 seconds at each temperature. The drop of coloured liquid was moved back to the start of the capillary tube before each reading was taken. The results are shown in Table 3.1.

For Examiner's Use

Table 3.1

temperature / °C	distance moved by drop of coloured liquid / mm
20	41
25	63
30	96
35	168
40	120

(b)

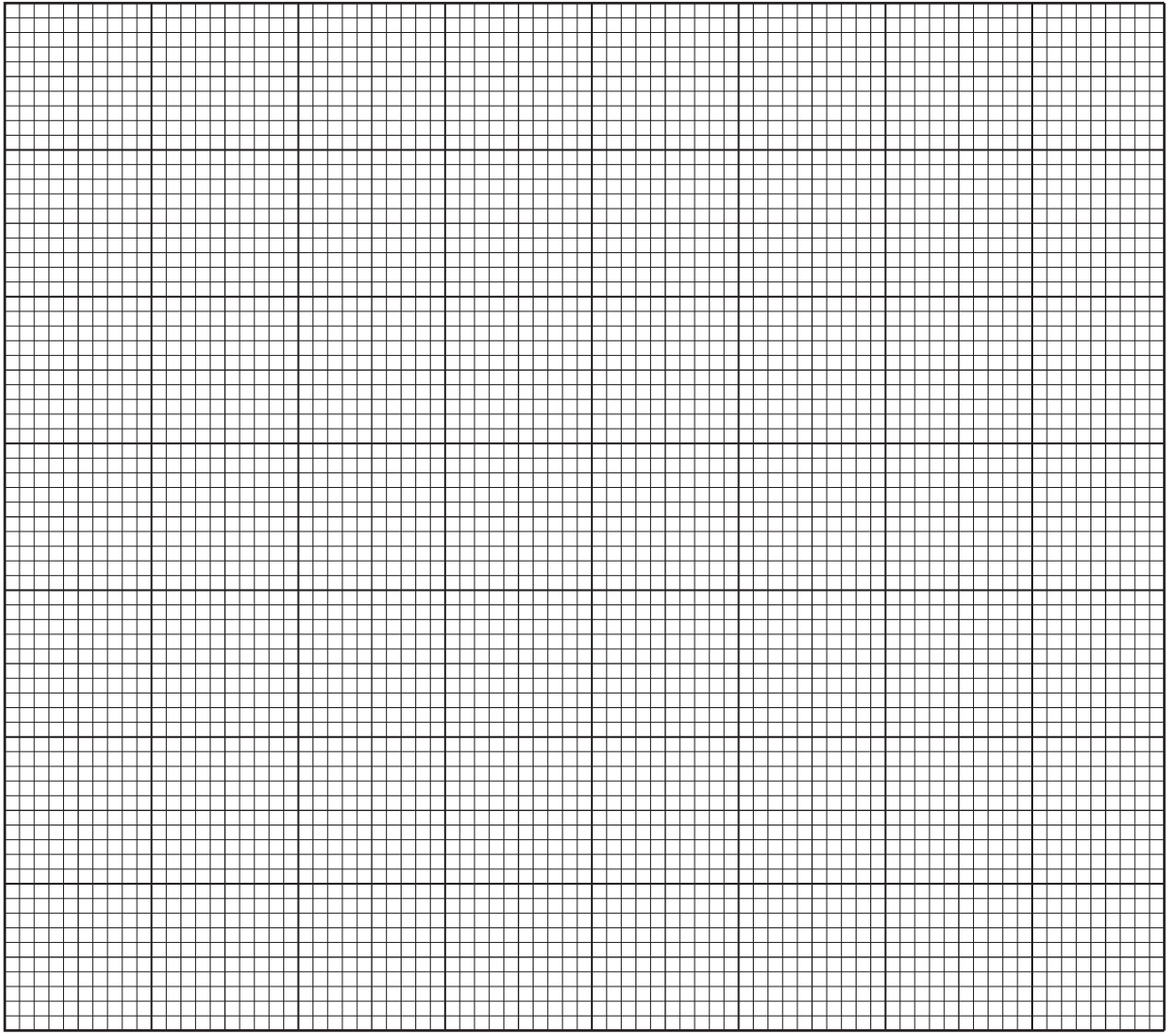

(i) Using the results given, plot a graph to show the effect of temperature on respiration.

[5]

For Examiner's Use

(ii) With reference to your graph, describe the effect of temperature on the respiration of the maggots.

.....

.....

.....

..... [3]

(iii) Explain the results at 35ºC.

.....

.....

.....

..... [2]

[Total: 15]

BLANK PAGE

BLANK PAGE

BLANK PAGE

Copyright Acknowledgements:

Question 2 Fig. 2.1 © http://perso.wanadoo.fr/laurent.marzec/pisidia.htm

Permission to reproduce items where third-party owned material protected by copyright is included has been sought and cleared where possible. Every reasonable effort has been made by the publisher (UCLES) to trace copyright holders, but if any items requiring clearance have unwittingly been included, the publisher will be pleased to make amends at the earliest possible opportunity.

University of Cambridge International Examinations is part of the University of Cambridge Local Examinations Syndicate (UCLES), which is itself a department of the University of Cambridge.