UNIVERSITY OF CAMBRIDGE INTERNATIONAL EXAMINATIONS
International General Certificate of Secondary Education

GEOGRAPHY **0460/11**

Paper 1 **May/June 2010**

INSERT

1 hour 45 minutes

READ THESE INSTRUCTIONS FIRST

This Insert contains Photographs A and B for Question 2, Photographs C and D for Question 3 and Photographs E, F and Fig. 8 for Question 5.

This document consists of **5** printed pages and **3** blank pages.

DC (SJF5460/CGW) 13496/5
© UCLES 2010

UNIVERSITY of CAMBRIDGE
International Examinations

WWW.XTREMEPAPERS.NET

Photograph A for Question 2

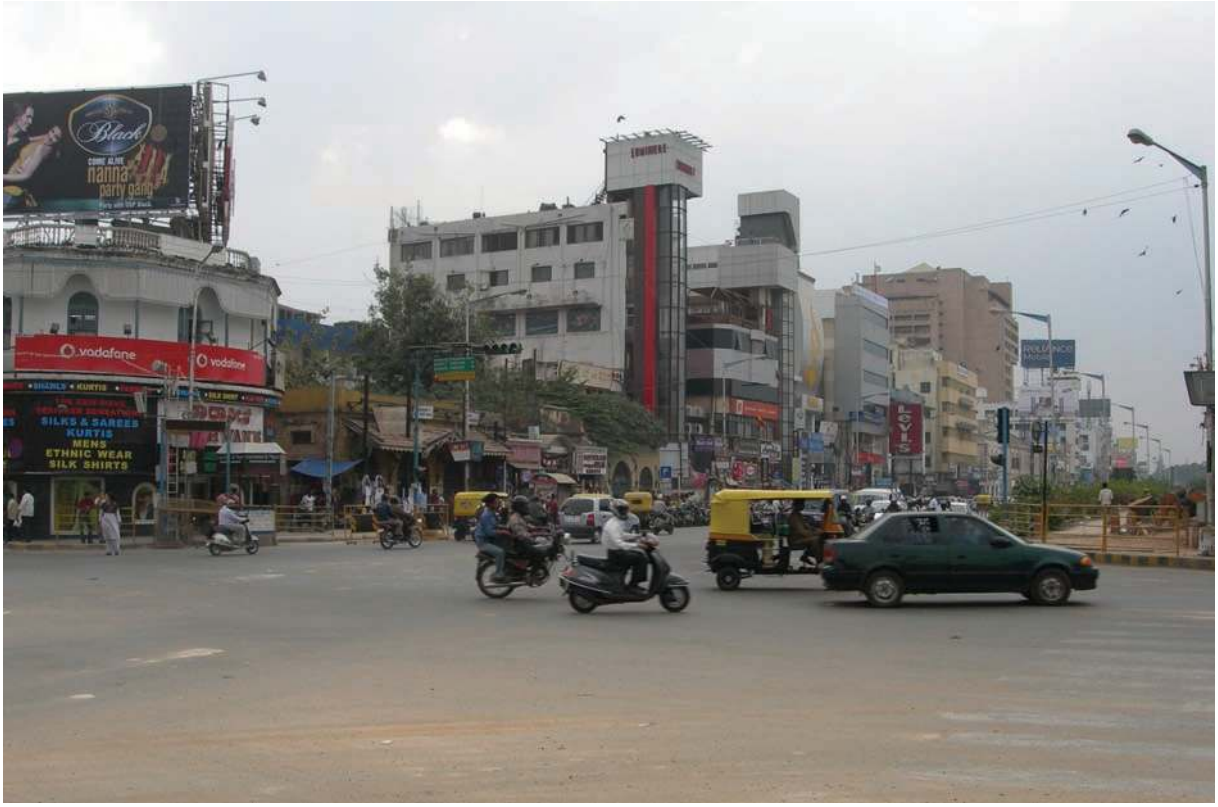

Photograph B for Question 2

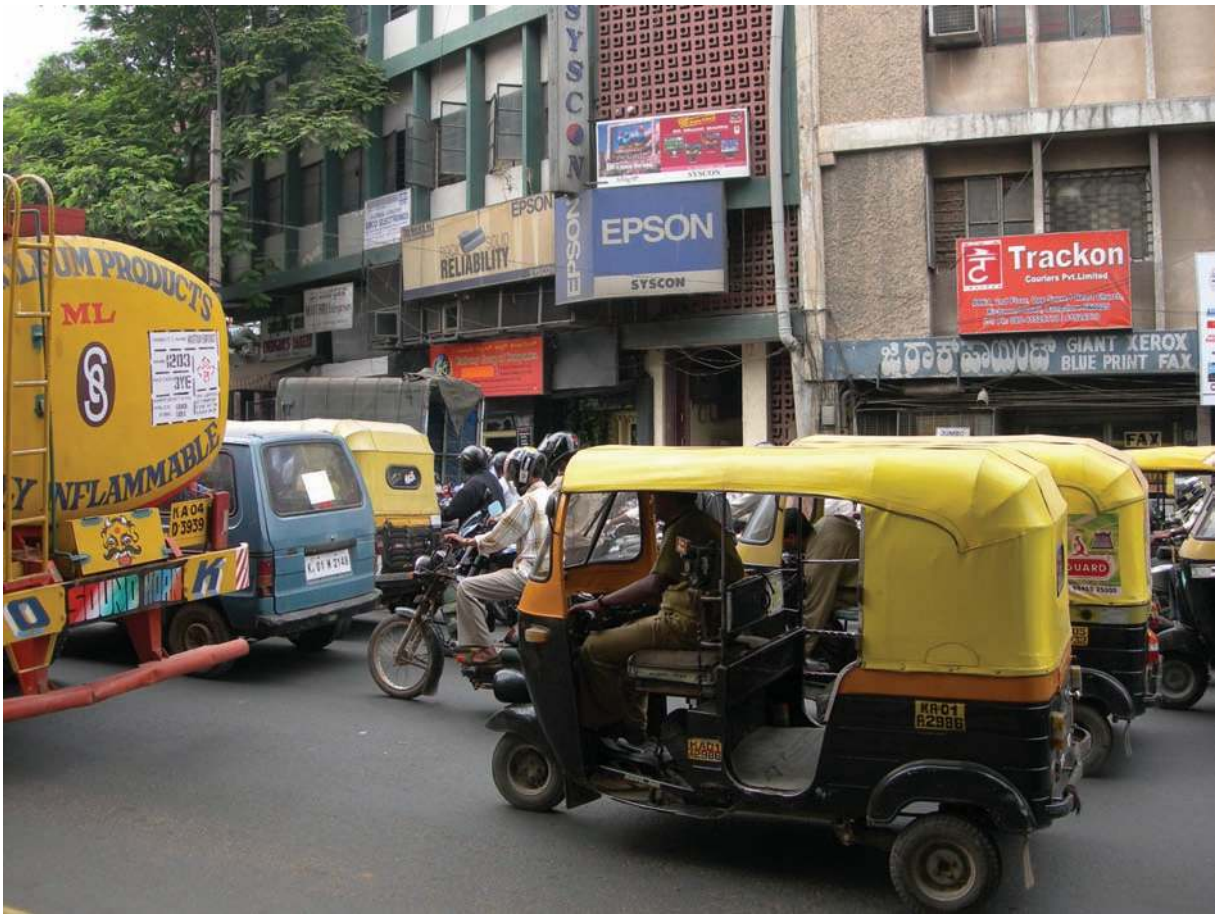

WWW.XTREMEPAPERS.NET

Photograph C for Question 3

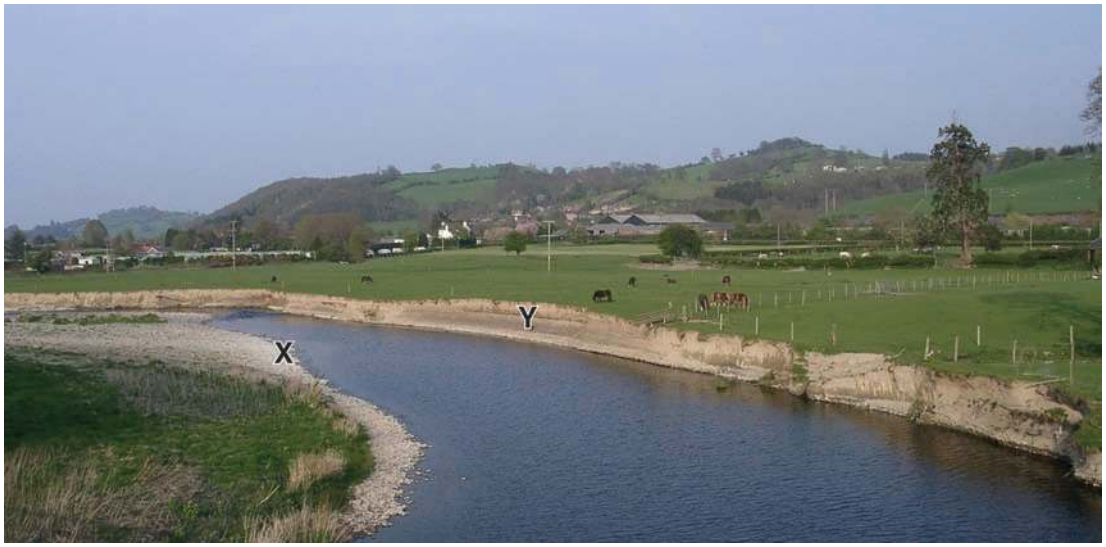

Photograph D for Question 3

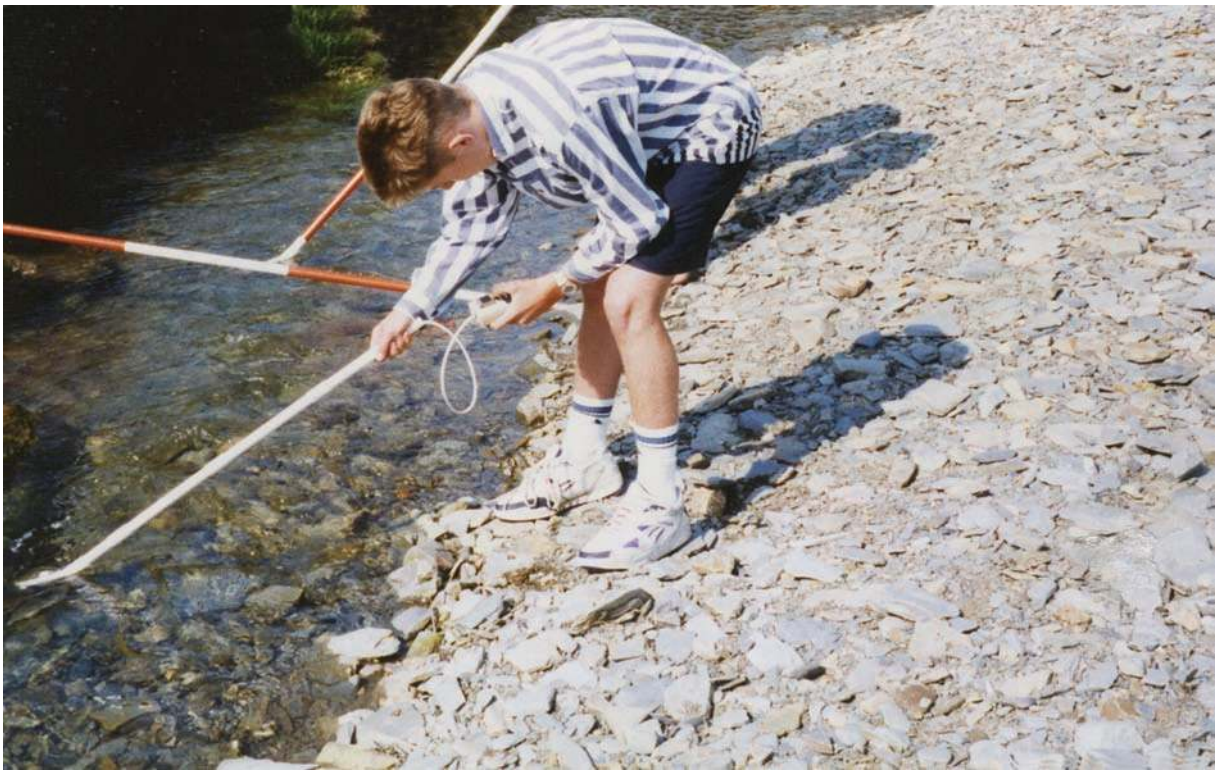

WWW.XTREMEPAPERS.NET

Photograph E for Question 5

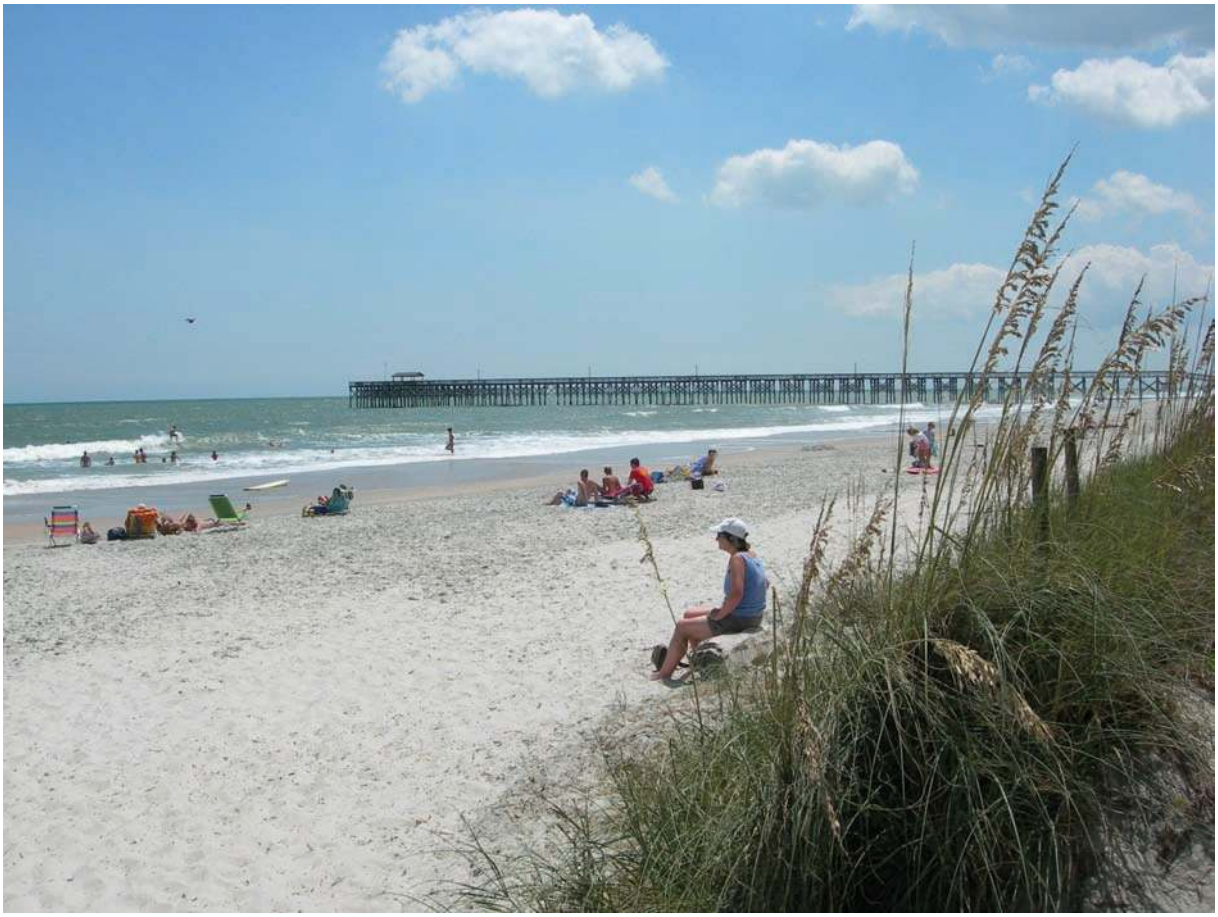

Photograph F for Question 5

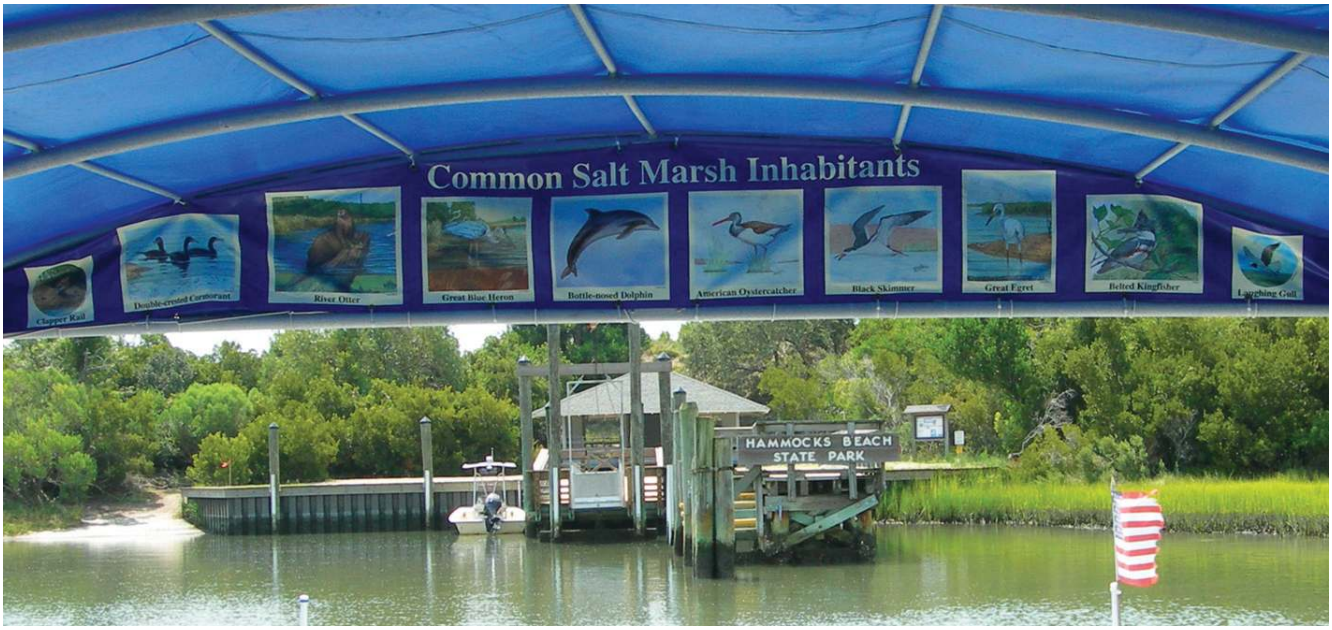

© UCLES 2010

WWW.XTREMEPAPERS.NET

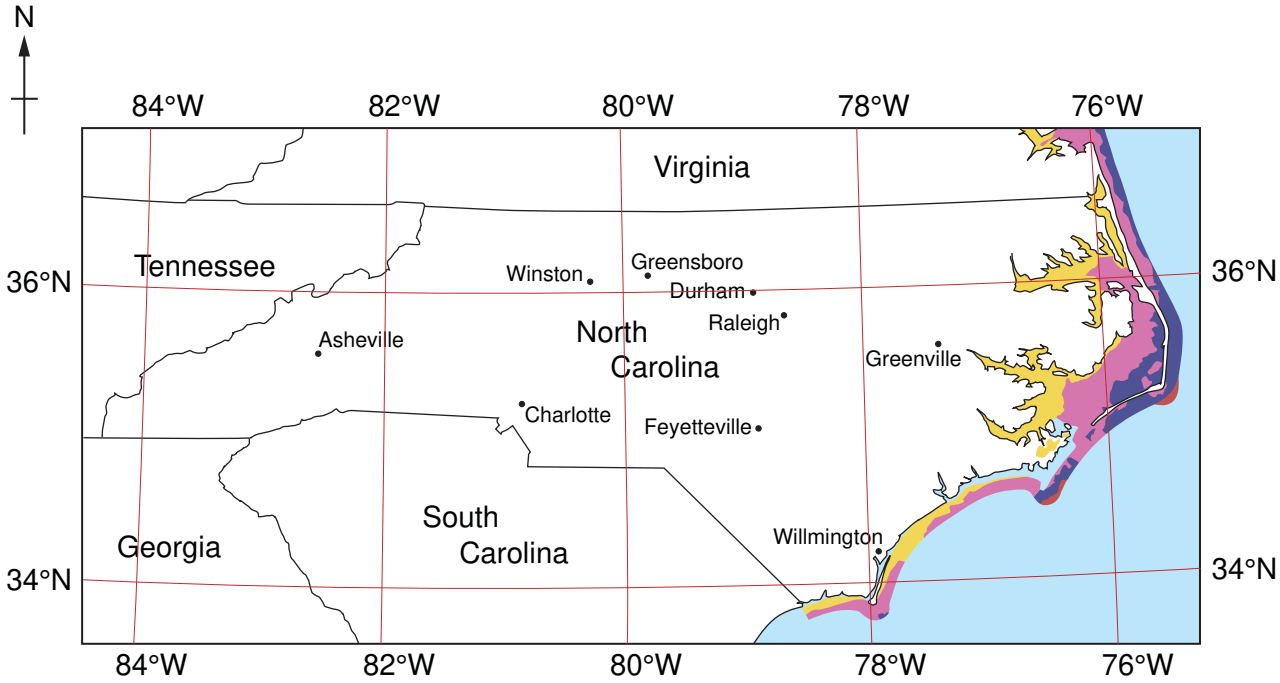

Fig. 8 for Question 5

Key

	wind power potential
	fair
	good
	excellent
	outstanding

0 40 80 120 160 200
km

WWW.XTREMEPAPERS.NET

BLANK PAGE

© UCLES 2010

WWW.XTREMEPAPERS.NET

BLANK PAGE

© UCLES 2010

WWW.XTREMEPAPERS.NET

BLANK PAGE

Copyright Acknowledgements:

Permission to reproduce items where third-party owned material protected by copyright is included has been sought and cleared where possible. Every reasonable effort has been made by the publisher (UCLES) to trace copyright holders, but if any items requiring clearance have unwittingly been included, the publisher will be pleased to make amends at the earliest possible opportunity.

University of Cambridge International Examinations is part of the Cambridge Assessment Group. Cambridge Assessment is the brand name of University of Cambridge Local Examinations Syndicate (UCLES), which is itself a department of the University of Cambridge.

© UCLES 2010

WWW.XTREMEPAPERS.NET