UNIVERSITY OF CAMBRIDGE INTERNATIONAL EXAMINATIONS
International General Certificate of Secondary Education

**GEOGRAPHY** **0460/13**

Paper 1 **October/November 2010**

INSERT

**1 hour 45 minutes**

**READ THESE INSTRUCTIONS FIRST**

This Insert contains Photographs A and B for Question 2, Photograph C for Question 4, Figs 8A and 8B for Question 5 and Photograph D for Question 6.

This document consists of **5** printed pages and **3** blank pages.

DC (CW/SW) 23286/5
© UCLES 2010

UNIVERSITY *of* CAMBRIDGE
International Examinations



WWW.XTREMEPAPERS.NET

**Photograph A showing area A for Question 2**

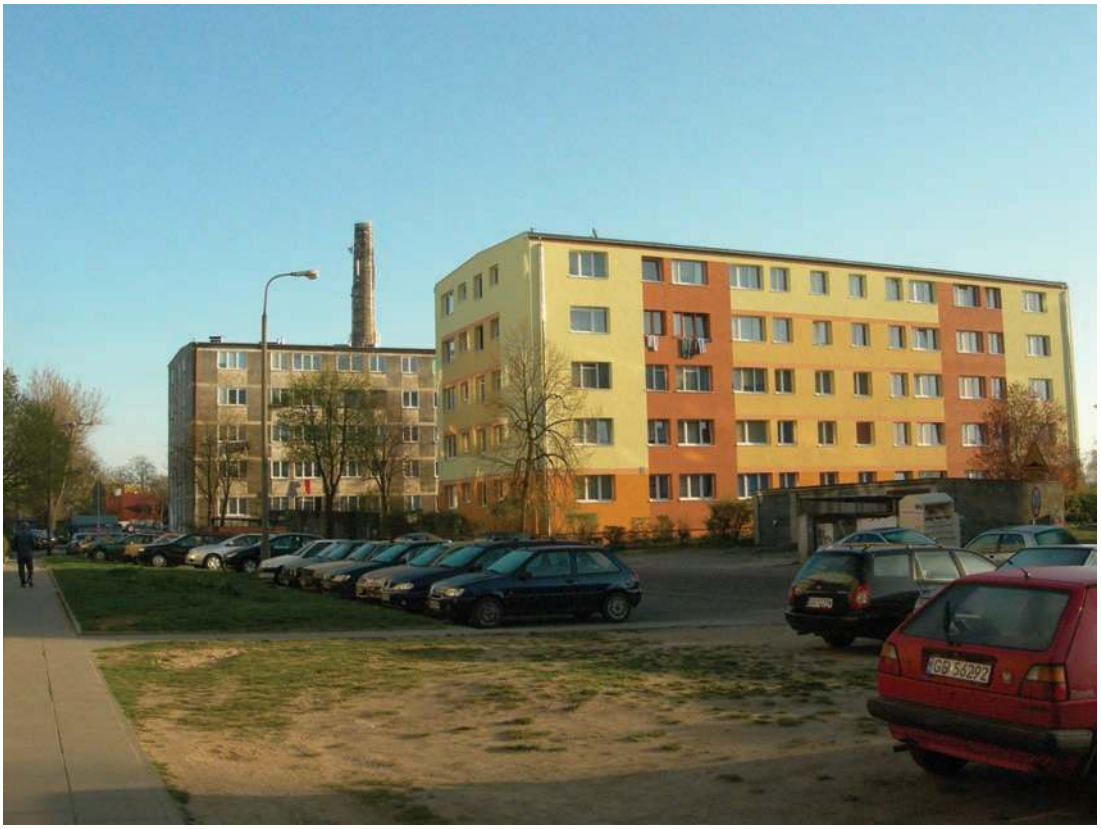

**Photograph B showing area B for Question 2**

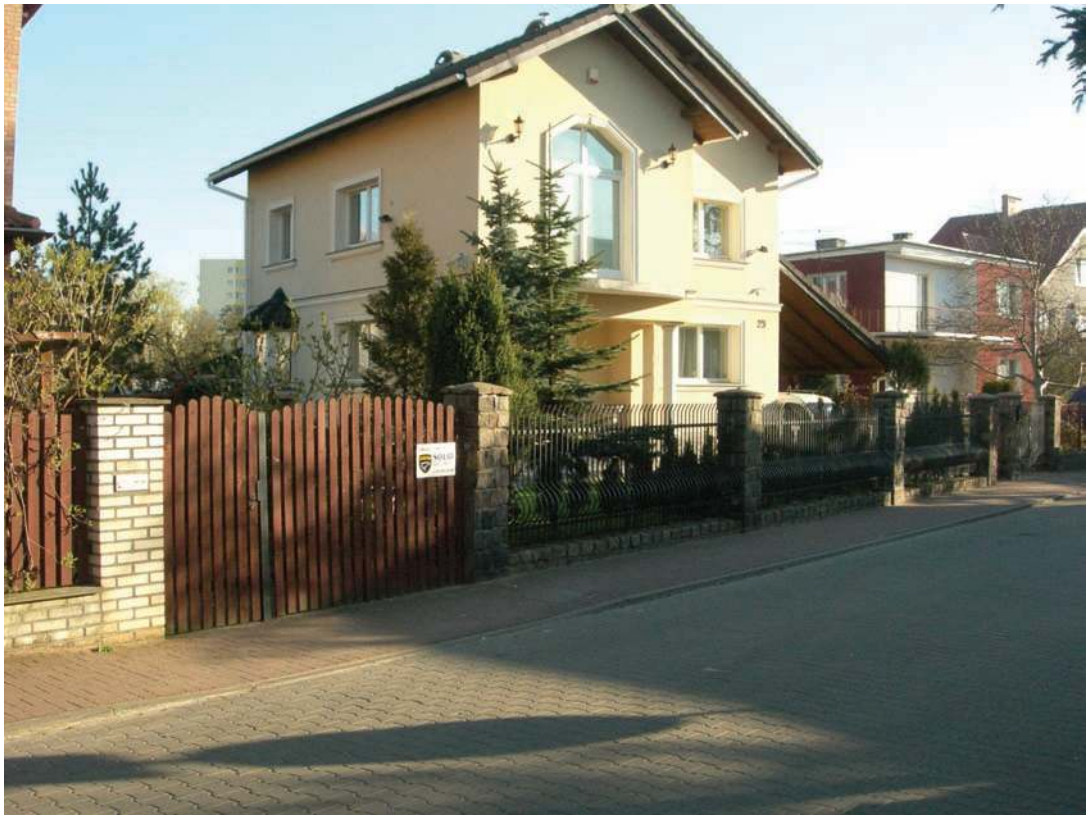

© UCLES 2010


WWW.XTREMEPAPERS.NET

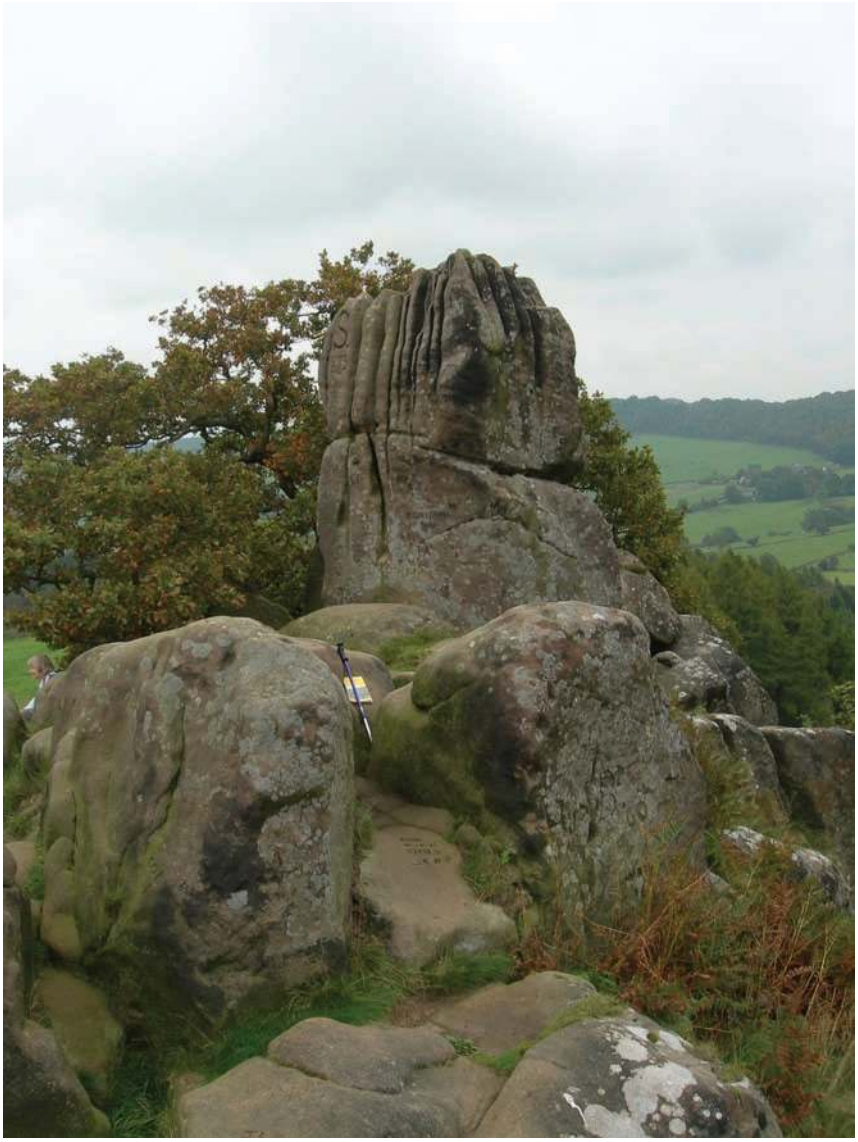

**Photograph C for Question 4**

WWW.XTREMEPAPERS.NET

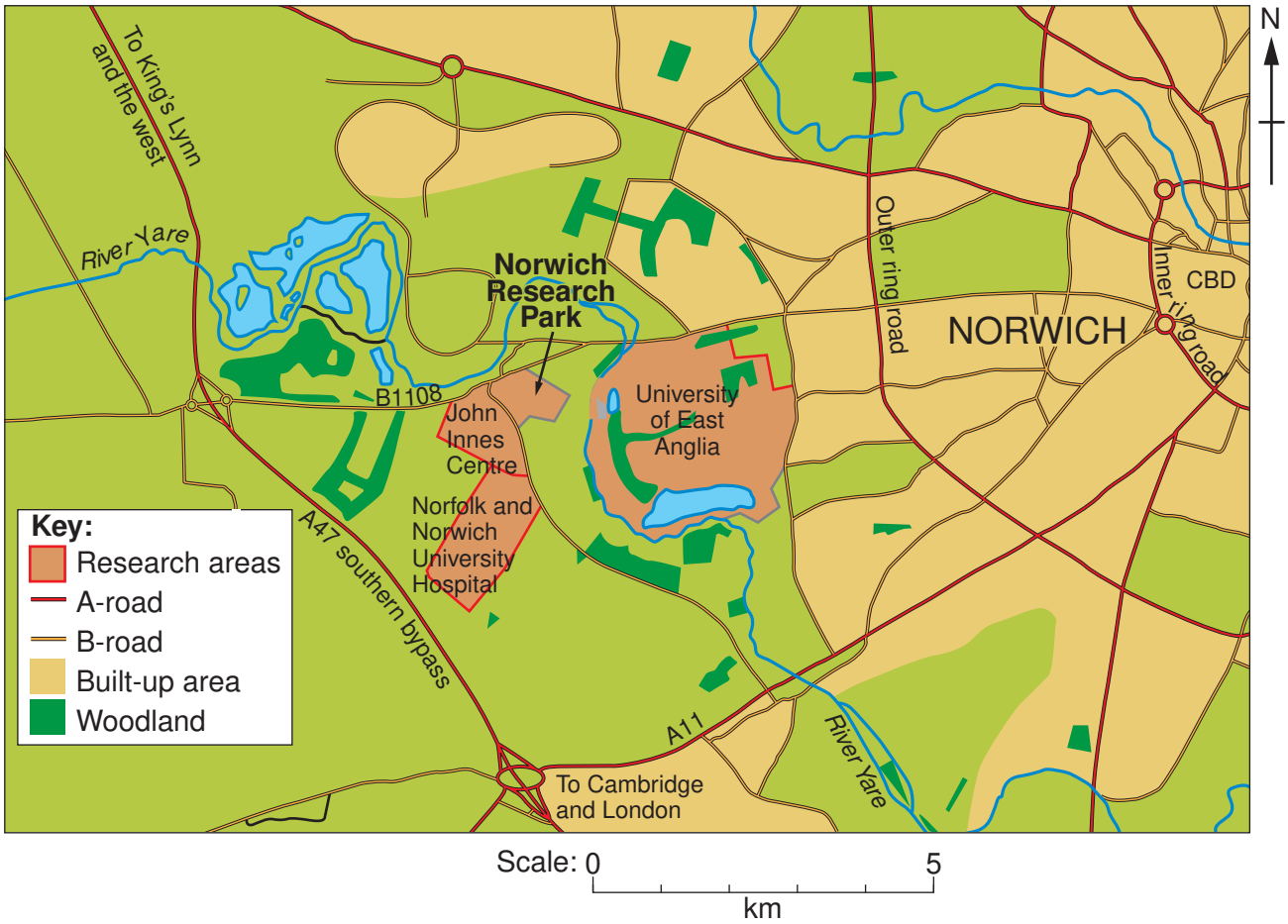

**Fig. 8A for Question 5**

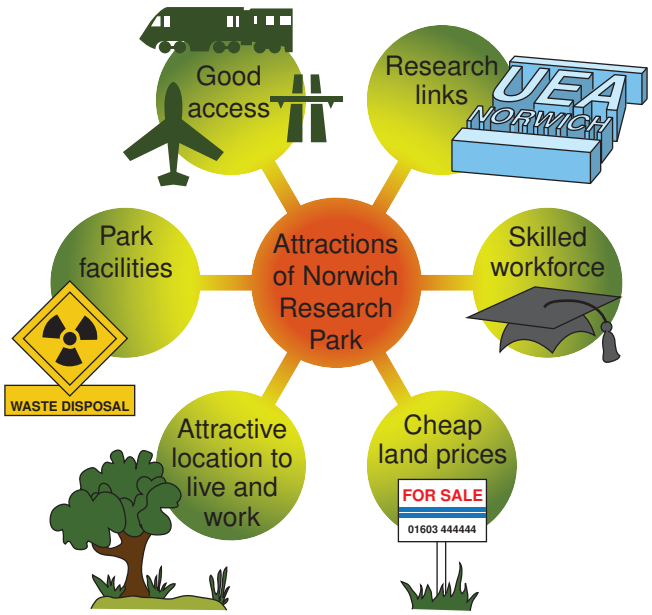

**Fig. 8B for Question 5**

WWW.XTREMEPAPERS.NET

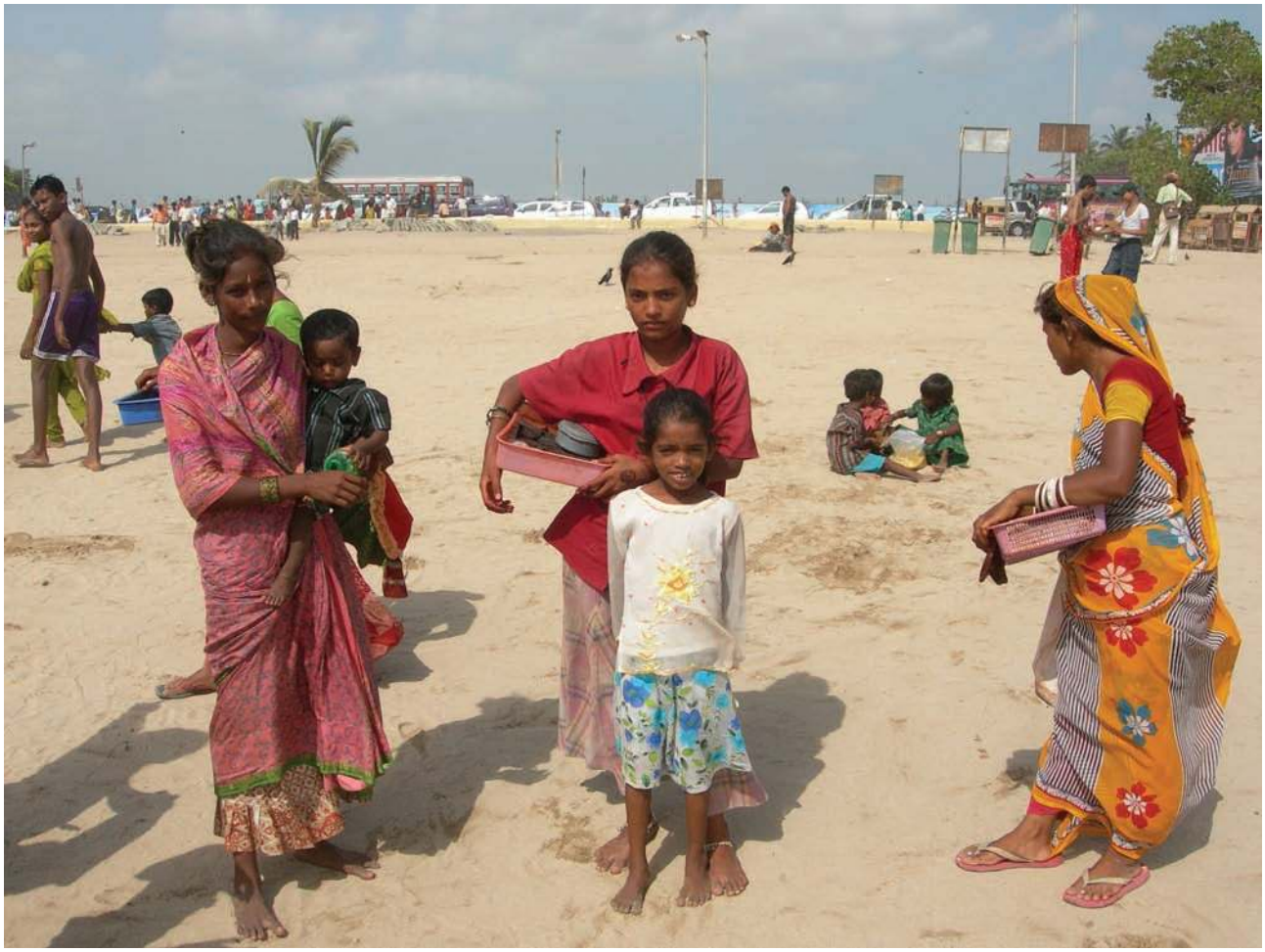

**Photograph D for Question 6**

© UCLES 2010


WWW.XTREMEPAPERS.NET

**BLANK PAGE**

© UCLES 2010

WWW.XTREMEPAPERS.NET

**BLANK PAGE**

© UCLES 2010

WWW.XTREMEPAPERS.NET

**BLANK PAGE**

University of Cambridge International Examinations is part of the Cambridge Assessment Group. Cambridge Assessment is the brand name of University of Cambridge Local Examinations Syndicate (UCLES), which is itself a department of the University of Cambridge.

© UCLES 2010



WWW.XTREMEPAPERS.NET