www.XtremePapers.com

UNIVERSITY OF CAMBRIDGE INTERNATIONAL EXAMINATIONS
International General Certificate of Secondary Education

**CO-ORDINATED SCIENCES** **0654/13**

Paper 1 Multiple Choice **October/November 2011**

**45 minutes**

Additional Materials: Multiple Choice Answer Sheet
Soft clean eraser
Soft pencil (type B or HB is recommended)

*4730860197*

**READ THESE INSTRUCTIONS FIRST**

Write in soft pencil.
Do not use staples, paper clips, highlighters, glue or correction fluid.
Write your name, Centre number and candidate number on the Answer Sheet in the spaces provided unless this has been done for you.

There are **forty** questions on this paper. Answer **all** questions. For each question there are four possible answers **A**, **B**, **C** and **D**.
Choose the **one** you consider correct and record your choice in **soft pencil** on the separate Answer Sheet.

**Read the instructions on the Answer Sheet very carefully.**

Each correct answer will score one mark. A mark will not be deducted for a wrong answer.
Any rough working should be done in this booklet.
A copy of the Periodic Table is printed on page **16**.

This document consists of **16** printed pages.


© UCLES 2011

**1**

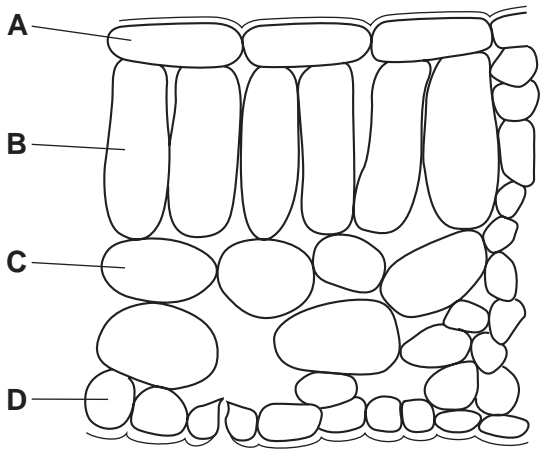

The diagram shows a section through a leaf.

Which layer of cells produces most sugar?

**2**

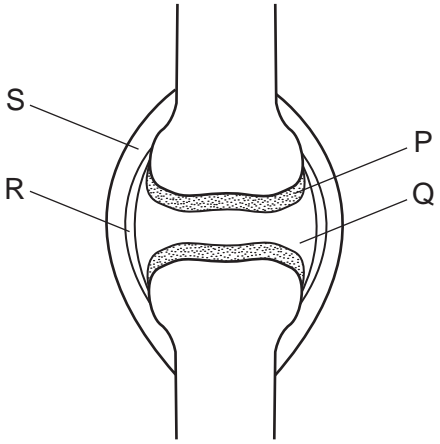

The diagram shows a synovial joint.

Which two parts prevent friction between the bones?

**A** P and Q **B** P and R **C** Q and R **D** Q and S

**3** The binomial name for a tiger is *Panthera tigris* and for a lion, *Panthera leo*.

What do the scientific names show?

Lions and tigers

**A** are both in the same species.

**B** are genetically identical.

**C** can interbreed.

**D** have many features in common.

**4**

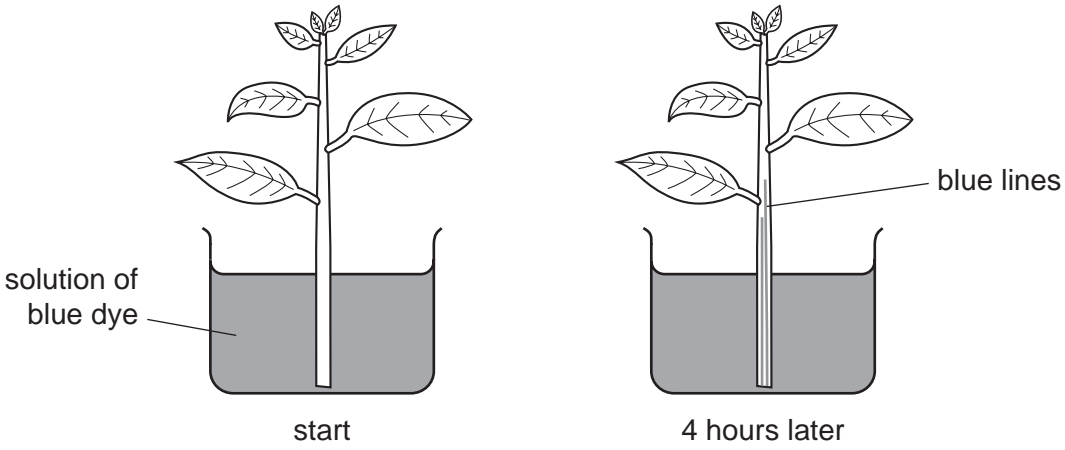

The diagram shows a shoot of a plant with a transparent stem in a solution of blue dye.

What do the blue lines in the stem show?

**A** The dye is drawn up the phloem in the stem.

**B** The dye moves up the stem by diffusion.

**C** The dye shows liquid can circulate in the stem.

**D** The dye travels through tubes in the stem.

**5** A swollen abdomen caused by kwashiorkor is a symptom of a lack of which dietary constituent?

**A** carbohydrate

**B** fat

**C** fibre

**D** protein

**6** Why is a leaf first dipped into hot water when performing the starch test?

**A** to make its membranes permeable

**B** to make starch soluble

**C** to remove air from intercellular spaces

**D** to remove chlorophyll

**7**

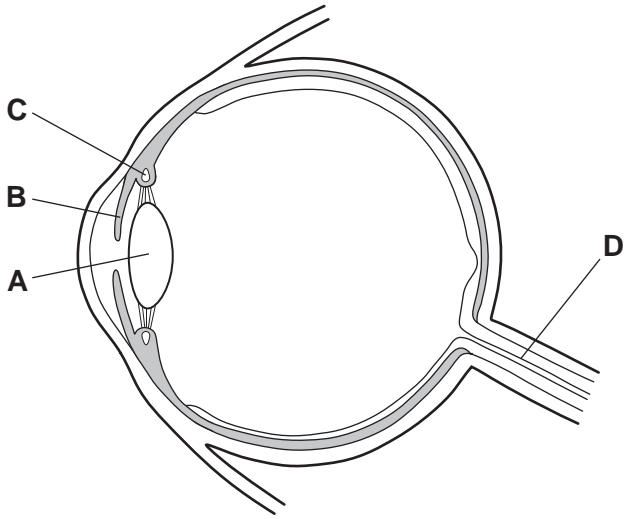

The diagram shows a section through the eye.

When a person moves from shade into bright sunlight, a reflex action takes place.

Where does the response to bright sunlight occur?

**8**

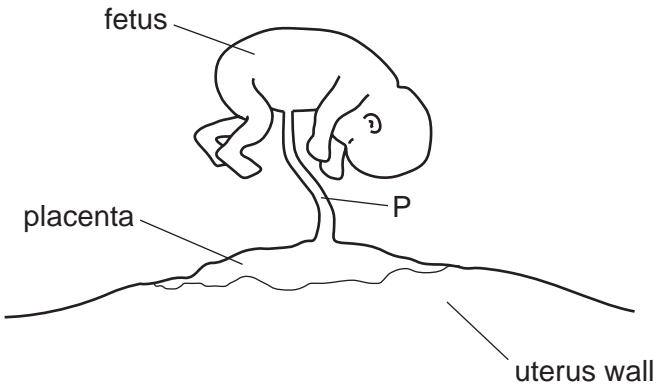

The diagram shows a fetus attached to its mother's uterus via the placenta.

What is carried in structure P?

| | mother's blood | fetus's blood | oxygenated blood | deoxygenated blood |
|---|---|---|---|---|
| **A** | ✓ | ✗ | ✓ | ✗ |
| **B** | ✓ | ✗ | ✗ | ✓ |
| **C** | ✗ | ✓ | ✓ | ✓ |
| **D** | ✗ | ✓ | ✗ | ✓ |

key
✓ = carried in P
✗ = not carried in P

**9**

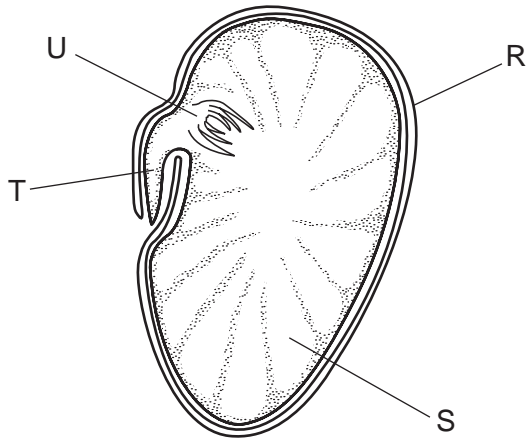

The diagram shows a section through a bean seed.

What are the labelled parts?

| | cotyledon | plumule | radicle | testa |
|---|---|---|---|---|
| **A** | R | T | U | S |
| **B** | R | U | T | S |
| **C** | S | T | U | R |
| **D** | S | U | T | R |

**10**

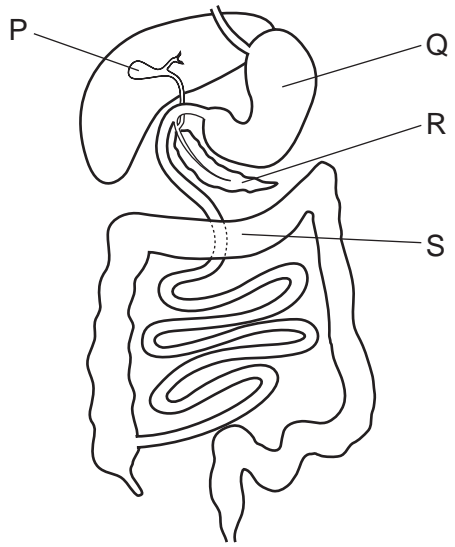

The diagram shows some parts of the alimentary canal and its associated organs.

Which organs produce digestive enzymes?

**A** P and Q **B** Q and R **C** R and S **D** S and P

**11** Why is energy lost along a food chain?

**A** All plants and animals respire.

**B** Decomposers are at one end of a food chain.

**C** Energy enters a food chain only through plants.

**D** Not all animals feed on plants.

**12** The diagram shows a food chain.

phytoplankton → small fish → large fish → killer whale

Which are consumers?

**A** killer whales only

**B** killer whales and large fish only

**C** killer whales, large fish and small fish only

**D** phytoplankton only

**13** What is an allele?

**A** a pair of identical genes

**B** one of the forms of a gene

**C** the genetic make-up of a nucleus

**D** the result of two gametes fusing

**14** Which would be a liquid at 50 °C?

| | melting point °C | boiling point °C |
|---|---|---|
| **A** | –100 | 80 |
| **B** | –73 | –10 |
| **C** | –60 | 40 |
| **D** | 95 | 280 |

**15**

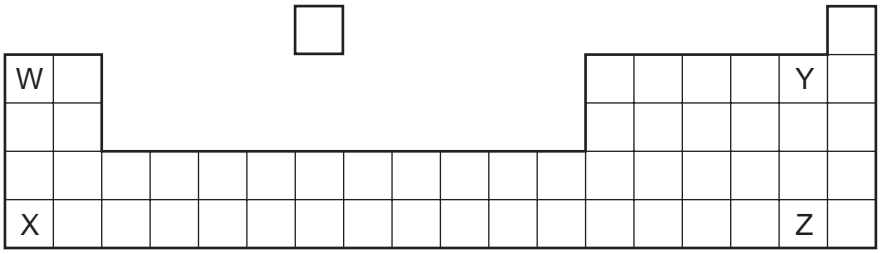

The diagram shows part of the Periodic Table.

Which two elements would be the most reactive in their group?

**A** W and Y **B** W and Z **C** X and Y **D** X and Z

**16**

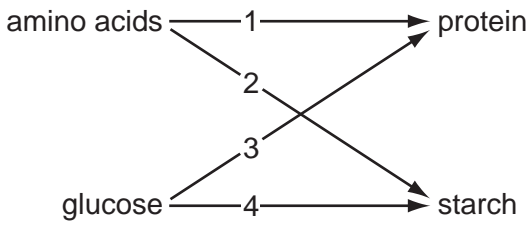

In the diagram below, the compounds on the left are monomers and those on the right are polymers.

Which two arrows link the monomer to the correct polymer?

**A** 1 and 2 **B** 1 and 4 **C** 2 and 3 **D** 3 and 4

**17** Processes used in the petrochemical industry include

1 cracking,

2 distillation.

For which of these processes is a catalyst used?

**A** both 1 and 2

**B** 1 only

**C** 2 only

**D** neither 1 nor 2

**18**

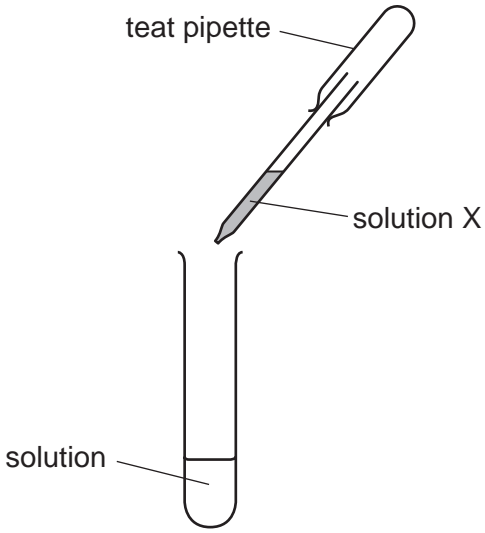

Using solution X, a student successfully tested for the presence of chloride ions.

What is solution X and the result of the test?

| | solution X | result |
|---|---|---|
| **A** | dilute sulfuric acid | yellow precipitate |
| **B** | dilute sulfuric acid | white precipitate |
| **C** | silver nitrate solution | yellow precipitate |
| **D** | silver nitrate solution | white precipitate |

**19**

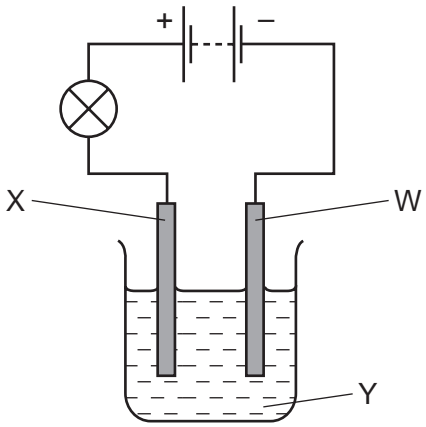

An experiment is set up to test the effect of electricity on solution Y.

What are the names of W, X and Y?

| | W | X | Y |
|---|---|---|---|
| **A** | anode | cathode | electrode |
| **B** | anode | cathode | electrolyte |
| **C** | cathode | anode | electrode |
| **D** | cathode | anode | electrolyte |

**20**

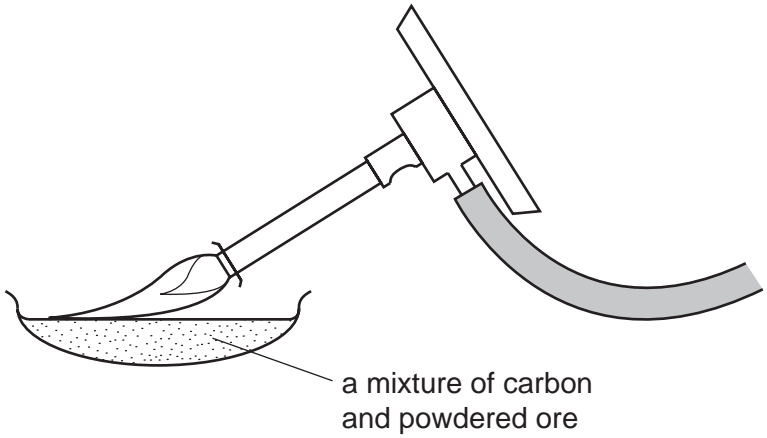

The diagram shows a metal being extracted from its powdered ore using carbon.

What happens to the ore in this reaction?

**A** It burns.

**B** It decomposes.

**C** It is oxidised.

**D** It is reduced.

**21** Diamond and silicon(IV) oxide are hard materials.

What could be the reason for this?

**A** They are compounds of non-metallic elements.

**B** They are naturally occurring materials.

**C** They have giant structures with covalent bonding.

**D** They have very high melting points.

**22** Which test and result show that a fertiliser contains nitrate ions?

| | test | result |
|---|---|---|
| **A** | warm with aqueous sodium hydroxide | gas turns litmus blue |
| **B** | warm with aqueous sodium hydroxide | gas turns litmus red |
| **C** | warm with aqueous sodium hydroxide, then add aluminium metal | gas turns litmus blue |
| **D** | warm with aqueous sodium hydroxide, then add aluminium metal | gas turns litmus red |

**23** Why is an analgesic used in medicine?

**A** as a painkiller

**B** as a vitamin

**C** to kill bacteria

**D** to kill viruses

**24** What happens when an acid reacts with an alkali?

**A** Neutralisation takes place and the temperature falls.

**B** Neutralisation takes place and the temperature rises.

**C** Reduction takes place and the temperature falls.

**D** Reduction takes place and the temperature rises.

**25** Which is a solid fossil fuel?

**A** coal

**B** oil

**C** sugar

**D** wood

**26**

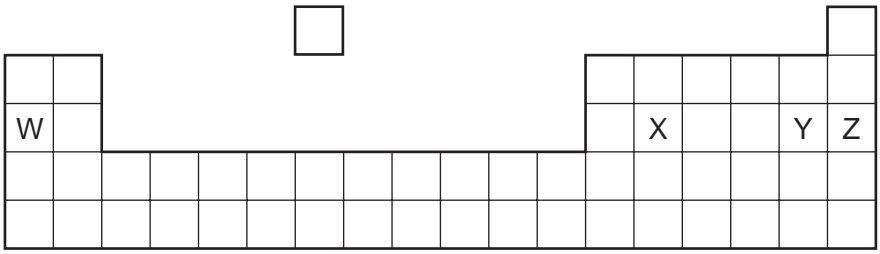

The positions of four elements are shown in part of the Periodic Table.

Which elements form a bond by sharing electrons?

**A** W and X **B** W and Y **C** X and Y **D** Y and Z

**27** Salad dressing contains oil dispersed in water.

What is the name of this type of colloidal system?

**A** emulsion

**B** gel

**C** sol

**D** solution

**28** Which of the following is a unit of density?

**A** $cm^3/g$ **B** $g/cm^2$ **C** $g/cm^3$ **D** $kg/m^2$

**29**

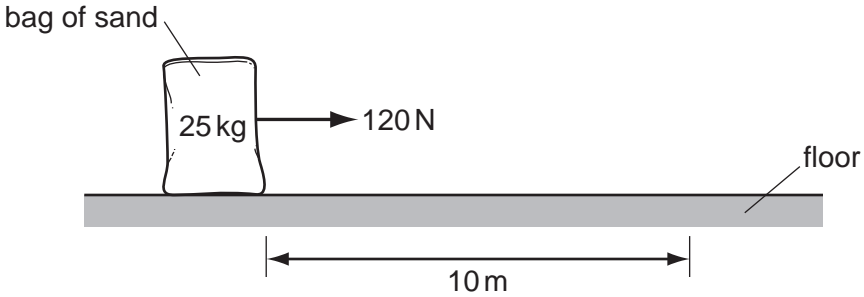

A horizontal force of 120 N is used to pull a 25 kg bag of sand 10 m along a floor.

How much work is done by the force?

**A** 2.5 J **B** 12 J **C** 250 J **D** 1200 J

**30**

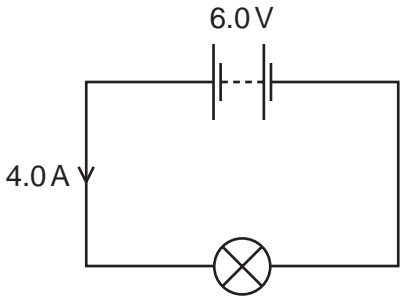

The circuit shows a lamp connected to a 6.0 V battery.

A current of 4.0 A flows in the circuit for 20 s.

How much charge flows through the lamp?

**A** 120 C **B** 80 C **C** 24 C **D** 0.20 C

**31**

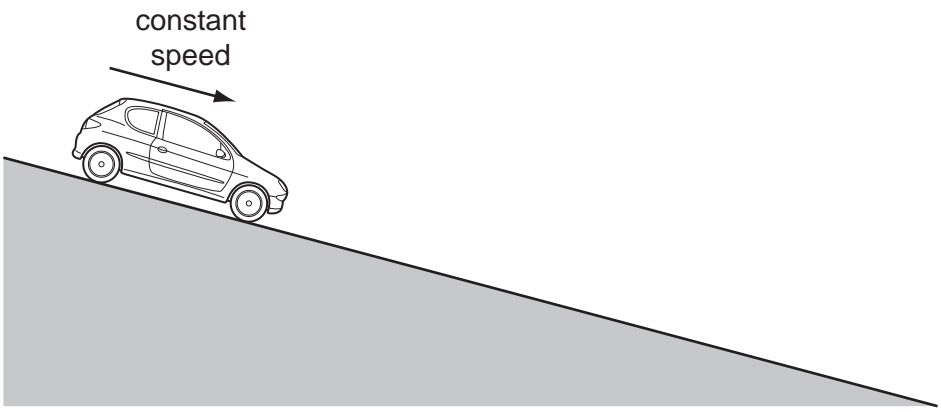

A car rolls down a hill at a constant speed.

Which row describes the friction force and the unbalanced force acting on the car?

| | friction force | unbalanced force |
|---|---|---|
| **A** | acts downhill | acts downhill |
| **B** | acts uphill | acts downhill |
| **C** | acts uphill | is zero |
| **D** | is zero | is zero |

**32** Which type of electromagnetic waves are used for cooking?

**A** gamma rays

**B** infra-red waves

**C** ultraviolet waves

**D** X-rays

**33** A girl of mass 50 kg is running at 6.0 m / s.

What is her momentum?

**A** 300 J **B** 300 kg m / s **C** 900 J **D** 900 kg m / s

**34**

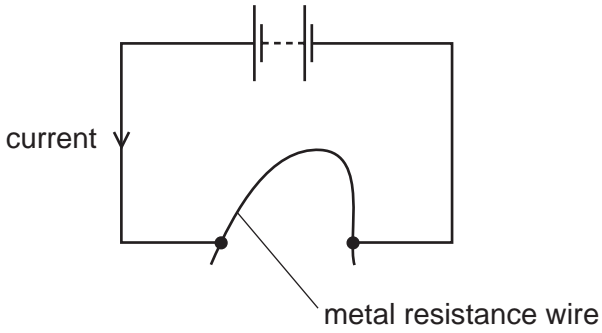

A student connects a length of metal resistance wire to a battery.

The student wishes to increase the current in the resistance wire.

Which change would do this?

**A** Connect a second wire in series with the first wire.

**B** Heat the wire.

**C** Shorten the wire.

**D** Use a thinner wire.

**35** A sky-diver jumps from a helicopter which is very high and not moving.

She does not open her parachute when she first jumps.

Which row describes her acceleration and the air resistance acting on her in the first few seconds as she falls?

| | acceleration | air resistance |
|---|---|---|
| **A** | constant | constant |
| **B** | constant | increasing |
| **C** | decreasing | constant |
| **D** | decreasing | increasing |

**36**

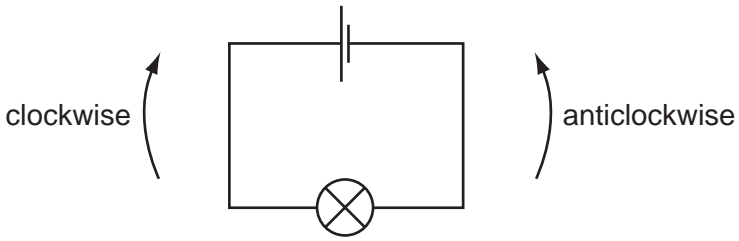

Charged particles flow in the circuit below.

What are the particles and which way do they flow?

| | particles | direction |
|---|---|---|
| **A** | electrons | clockwise |
| **B** | electrons | anticlockwise |
| **C** | protons | clockwise |
| **D** | protons | anticlockwise |

**37** What are the particles given off by the heated tungsten filament in a thermionic diode?

**A** alpha particles

**B** electrons

**C** neutrons

**D** protons

**38**

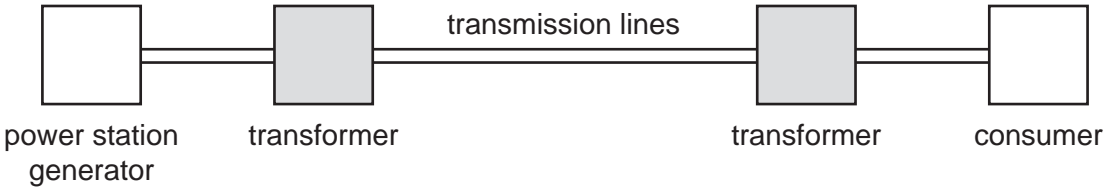

The diagram represents an electrical energy transmission system.

Why are the transformers used?

**A** to decrease the energy loss from the transmission lines

**B** to make the transmission lines safer

**C** to supply the consumer with energy at very high voltage

**D** to transmit the energy from the power station at low voltage

**39** A machine is claimed to be 100 % efficient.

For this to be true, which statement must be correct?

**A** All the energy put into it is changed into useful energy.

**B** It is very easy to use.

**C** It produces more energy than is put into it.

**D** It wastes a small amount of energy.

**40** A light bulb is marked '3.0 V, 6.0 W'.

How much current flows in the bulb when it operates at normal brightness?

**A** 0.50 A **B** 2.0 A **C** 6.0 A **D** 18 A

© UCLES 2011

# DATA SHEET
## The Periodic Table of the Elements

| Group I | Group II | | | | | | | | | | | Group III | Group IV | Group V | Group VI | Group VII | Group 0 |
|---|---|---|---|---|---|---|---|---|---|---|---|---|---|---|---|---|---|
| | | | | | | | 1 **H** Hydrogen 1 | | | | | | | | | | 4 **He** Helium 2 |
| 7 **Li** Lithium 3 | 9 **Be** Beryllium 4 | | | | | | | | | | | 11 **B** Boron 5 | 12 **C** Carbon 6 | 14 **N** Nitrogen 7 | 16 **O** Oxygen 8 | 19 **F** Fluorine 9 | 20 **Ne** Neon 10 |
| 23 **Na** Sodium 11 | 24 **Mg** Magnesium 12 | | | | | | | | | | | 27 **Al** Aluminium 13 | 28 **Si** Silicon 14 | 31 **P** Phosphorus 15 | 32 **S** Sulfur 16 | 35.5 **Cl** Chlorine 17 | 40 **Ar** Argon 18 |
| 39 **K** Potassium 19 | 40 **Ca** Calcium 20 | 45 **Sc** Scandium 21 | 48 **Ti** Titanium 22 | 51 **V** Vanadium 23 | 52 **Cr** Chromium 24 | 55 **Mn** Manganese 25 | 56 **Fe** Iron 26 | 59 **Co** Cobalt 27 | 59 **Ni** Nickel 28 | 64 **Cu** Copper 29 | 65 **Zn** Zinc 30 | 70 **Ga** Gallium 31 | 73 **Ge** Germanium 32 | 75 **As** Arsenic 33 | 79 **Se** Selenium 34 | 80 **Br** Bromine 35 | 84 **Kr** Krypton 36 |
| 85 **Rb** Rubidium 37 | 88 **Sr** Strontium 38 | 89 **Y** Yttrium 39 | 91 **Zr** Zirconium 40 | 93 **Nb** Niobium 41 | 96 **Mo** Molybdenum 42 | **Tc** Technetium 43 | 101 **Ru** Ruthenium 44 | 103 **Rh** Rhodium 45 | 106 **Pd** Palladium 46 | 108 **Ag** Silver 47 | 112 **Cd** Cadmium 48 | 115 **In** Indium 49 | 119 **Sn** Tin 50 | 122 **Sb** Antimony 51 | 128 **Te** Tellurium 52 | 127 **I** Iodine 53 | 131 **Xe** Xenon 54 |
| 133 **Cs** Caesium 55 | 137 **Ba** Barium 56 | 139 **La** Lanthanum 57 * | 178 **Hf** Hafnium 72 | 181 **Ta** Tantalum 73 | 184 **W** Tungsten 74 | 186 **Re** Rhenium 75 | 190 **Os** Osmium 76 | 192 **Ir** Iridium 77 | 195 **Pt** Platinum 78 | 197 **Au** Gold 79 | 201 **Hg** Mercury 80 | 204 **Tl** Thallium 81 | 207 **Pb** Lead 82 | 209 **Bi** Bismuth 83 | **Po** Polonium 84 | **At** Astatine 85 | **Rn** Radon 86 |
| **Fr** Francium 87 | 226 **Ra** Radium 88 | 227 **Ac** Actinium 89 † | | | | | | | | | | | | | | | |

| | | | | | | | | | | | | | |
|---|---|---|---|---|---|---|---|---|---|---|---|---|---|
| 140 **Ce** Cerium 58 | 141 **Pr** Praseodymium 59 | 144 **Nd** Neodymium 60 | **Pm** Promethium 61 | 150 **Sm** Samarium 62 | 152 **Eu** Europium 63 | 157 **Gd** Gadolinium 64 | 159 **Tb** Terbium 65 | 162 **Dy** Dysprosium 66 | 165 **Ho** Holmium 67 | 167 **Er** Erbium 68 | 169 **Tm** Thulium 69 | 173 **Yb** Ytterbium 70 | 175 **Lu** Lutetium 71 |
| 232 **Th** Thorium 90 | **Pa** Protactinium 91 | 238 **U** Uranium 92 | **Np** Neptunium 93 | **Pu** Plutonium 94 | **Am** Americium 95 | **Cm** Curium 96 | **Bk** Berkelium 97 | **Cf** Californium 98 | **Es** Einsteinium 99 | **Fm** Fermium 100 | **Md** Mendelevium 101 | **No** Nobelium 102 | **Lr** Lawrencium 103 |

*58-71 Lanthanoid series
†90-103 Actinoid series

Key

| a | |
|---|---|
| **X** | a = relative atomic mass |
| b | **X** = atomic symbol |
| | b = proton (atomic) number |

The volume of one mole of any gas is 24 $dm^3$ at room temperature and pressure (r.t.p.).

Permission to reproduce items where third-party owned material protected by copyright is included has been sought and cleared where possible. Every reasonable effort has been made by the publisher (UCLES) to trace copyright holders, but if any items requiring clearance have unwittingly been included, the publisher will be pleased to make amends at the earliest possible opportunity.

University of Cambridge International Examinations is part of the Cambridge Assessment Group. Cambridge Assessment is the brand name of University of Cambridge Local Examinations Syndicate (UCLES), which is itself a department of the University of Cambridge.

© UCLES 2011